Leer la Hora en Relojes Analógicos (A)

Nombre: _____ Fecha: _____

Lea cada hora y escríbala en el espacio debajo del reloj.

1.
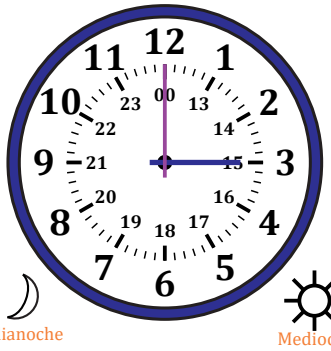

_____

2.
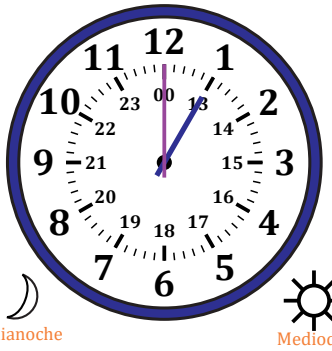

_____

3.
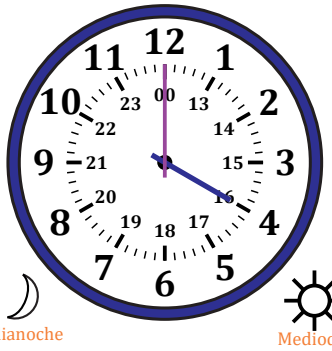

_____

4.
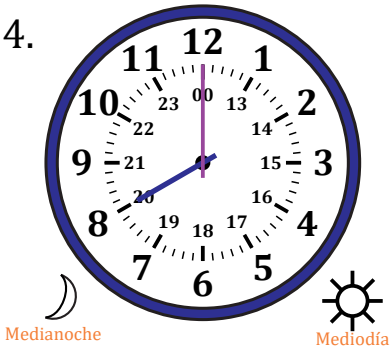

_____

5.
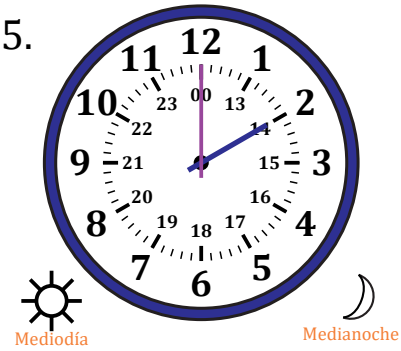

_____

6.
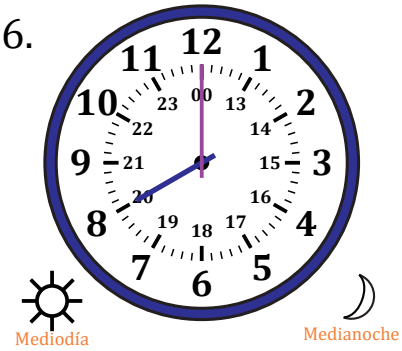

_____

7.
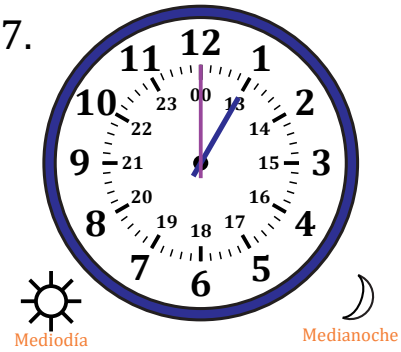

_____

8.
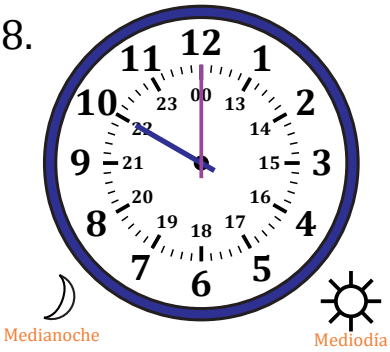

_____

9.
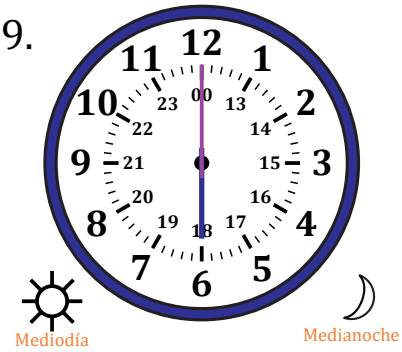

_____

10.
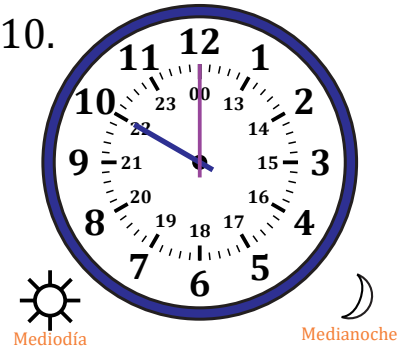

_____

11.
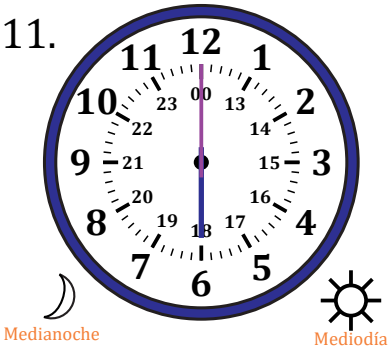

_____

12.
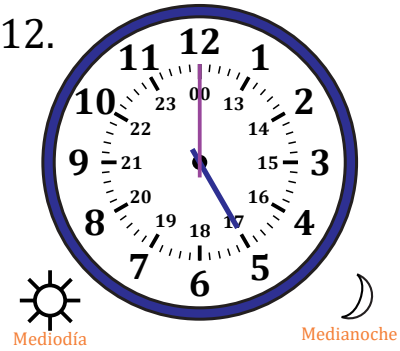

_____

Leer la Hora en Relojes Analógicos (A) Respuestas

Nombre: _____ Fecha: _____

Lea cada hora y escríbala en el espacio debajo del reloj.

1. 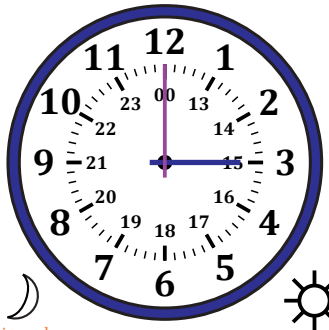

03:00

2. 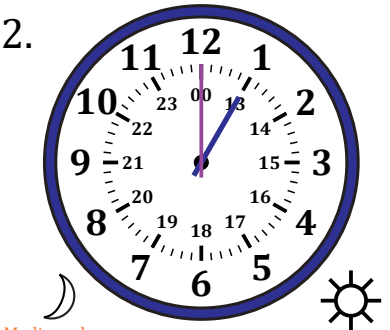

01:00

3. 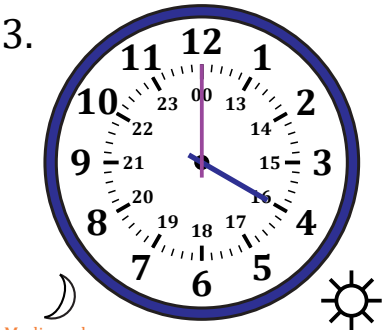

04:00

4. 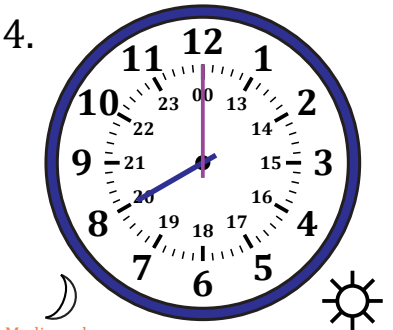

08:00

5. 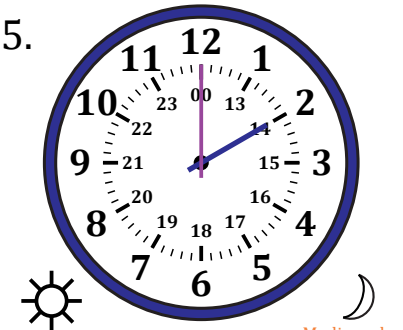

14:00

6. 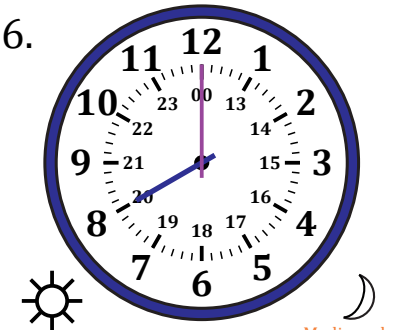

20:00

7. 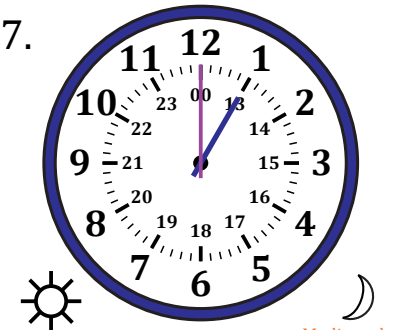

13:00

8. 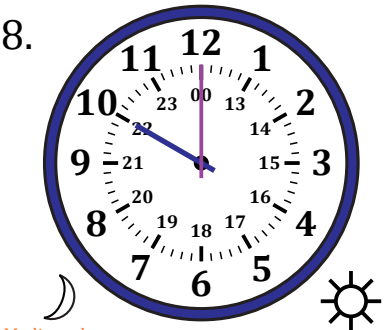

10:00

9. 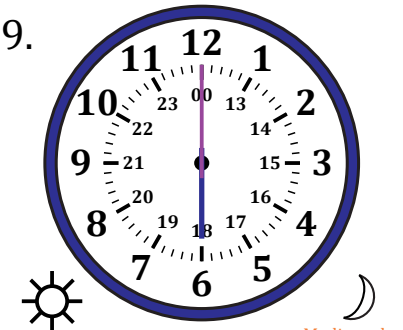

18:00

10. 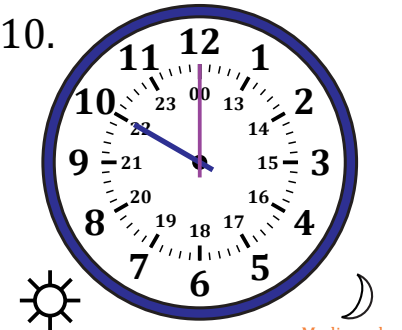

22:00

11. 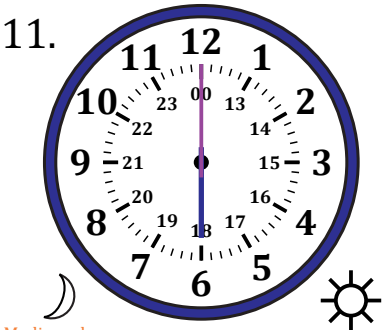

06:00

12. 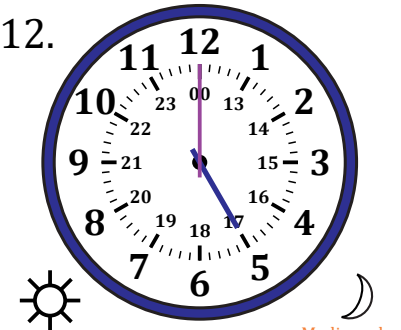

17:00

Leer la Hora en Relojes Analógicos (B)

Nombre: _____ Fecha: _____

Lea cada hora y escríbala en el espacio debajo del reloj.

1.
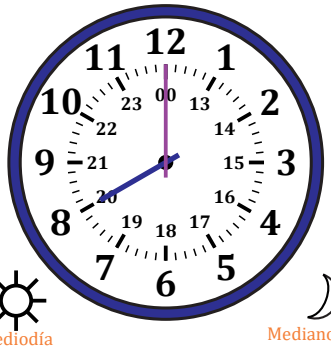

_____

2.
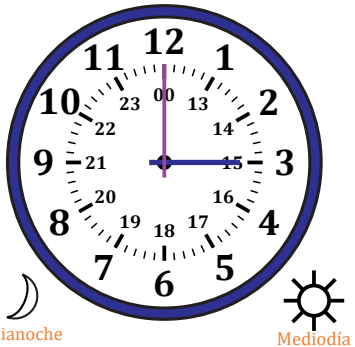

_____

3.
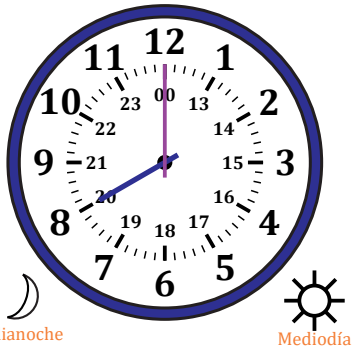

_____

4.
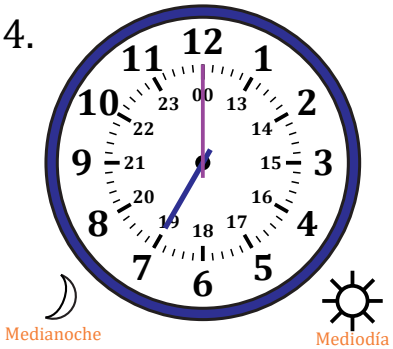

_____

5.
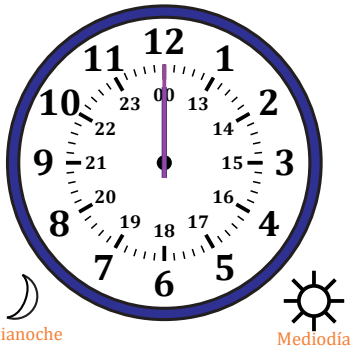

_____

6.
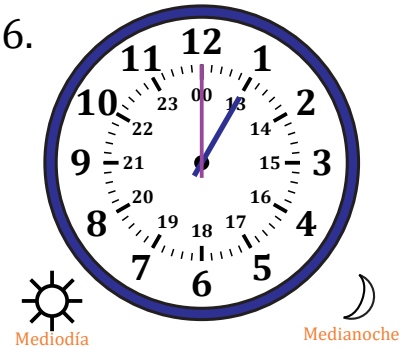

_____

7.
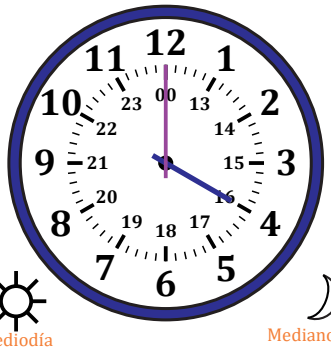

_____

8.
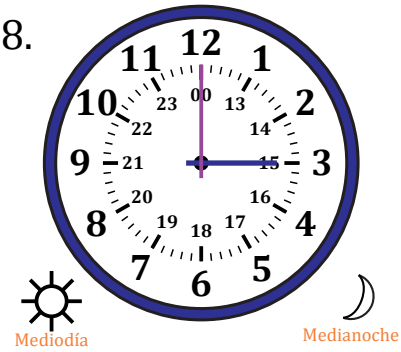

_____

9.
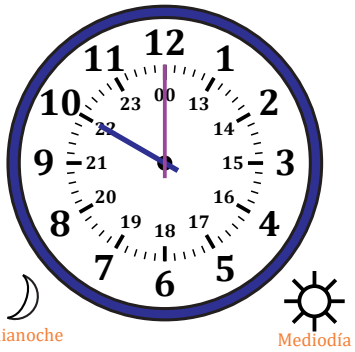

_____

10.
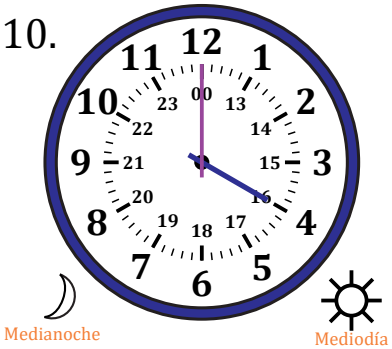

_____

11.
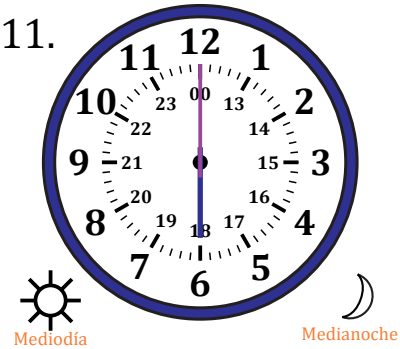

_____

12.
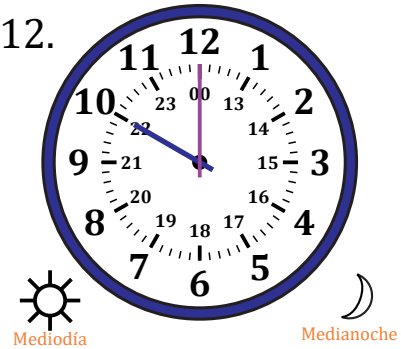

_____

Leer la Hora en Relojes Analógicos (B) Respuestas

Nombre: _____ Fecha: _____

Lea cada hora y escríbala en el espacio debajo del reloj.

1. 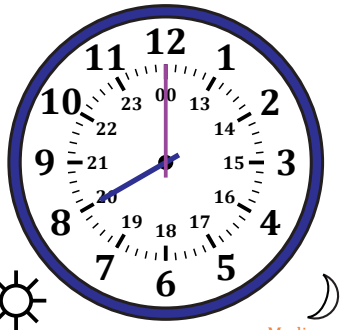

20:00

2. 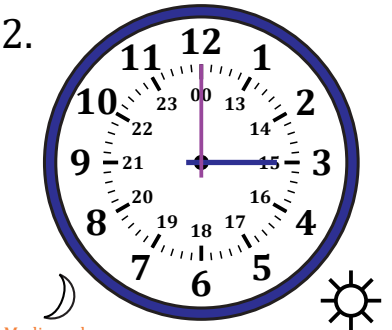

03:00

3. 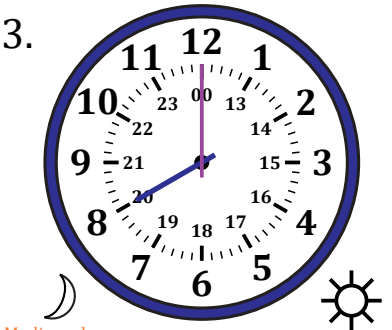

08:00

4. 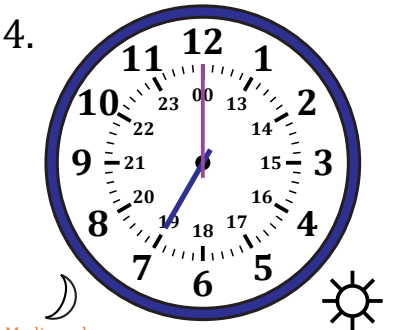

07:00

5. 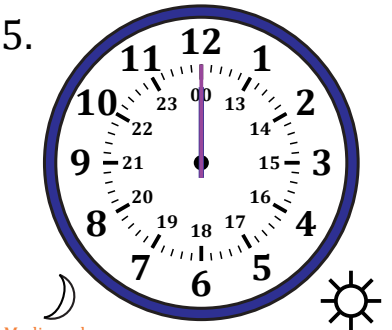

00:00

6. 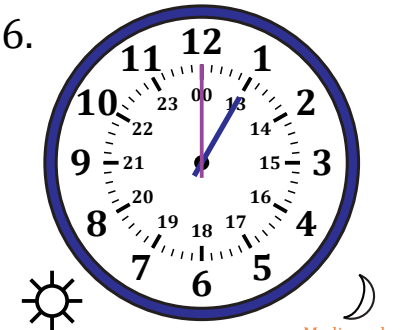

13:00

7. 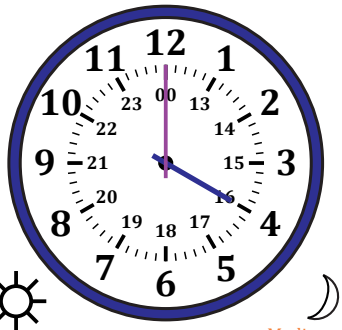

16:00

8. 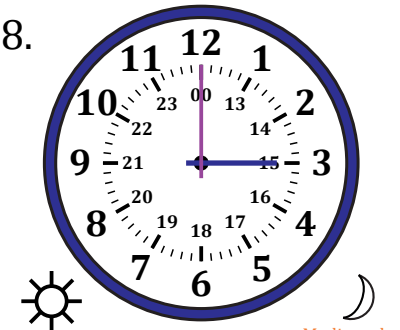

15:00

9. 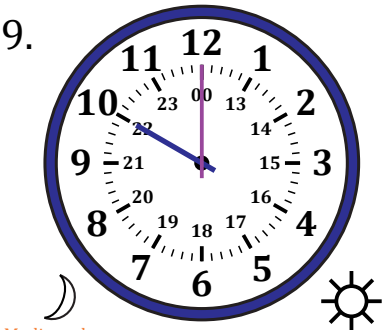

10:00

10. 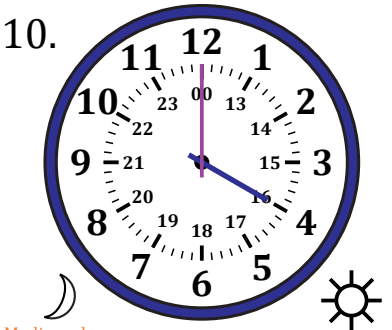

04:00

11. 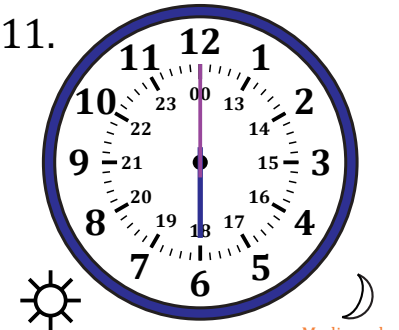

18:00

12. 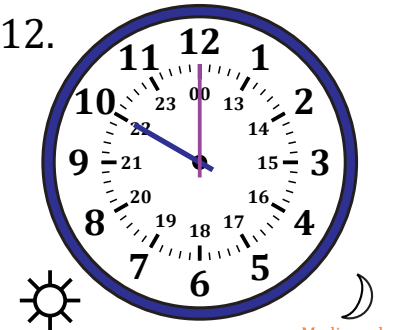

22:00

Leer la Hora en Relojes Analógicos (C)

Nombre: _____ Fecha: _____

Lea cada hora y escríbala en el espacio debajo del reloj.

1.
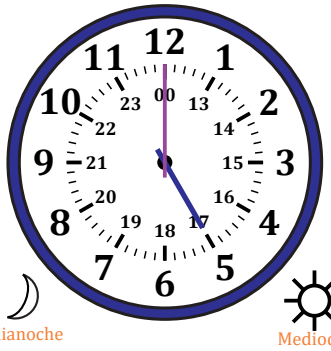

_____

2.
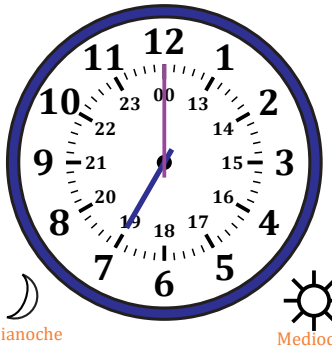

_____

3.
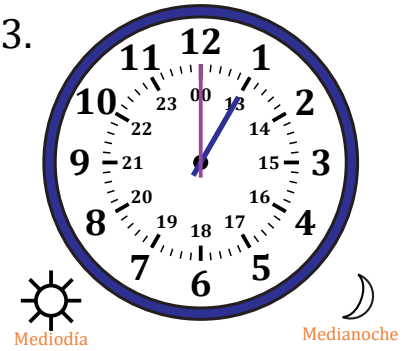

_____

4.
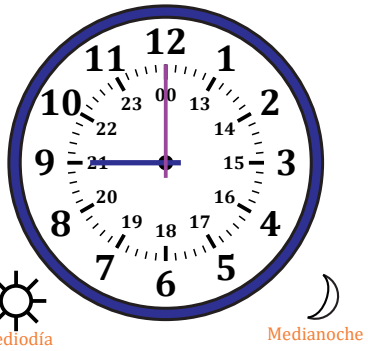

_____

5.
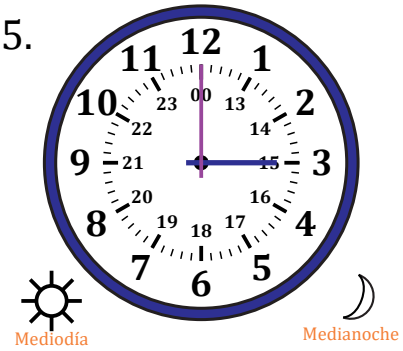

_____

6.
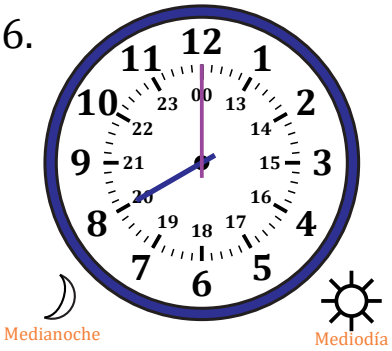

_____

7.
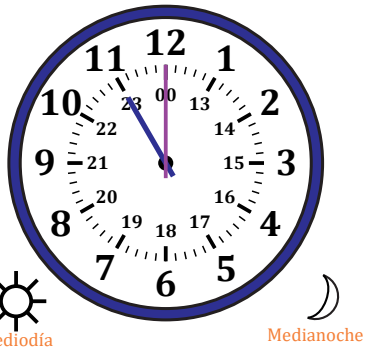

_____

8.
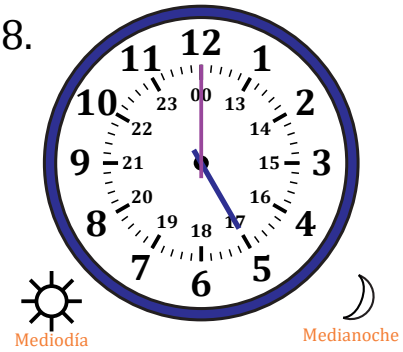

_____

9.
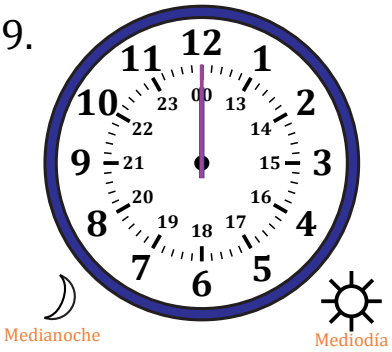

_____

10.
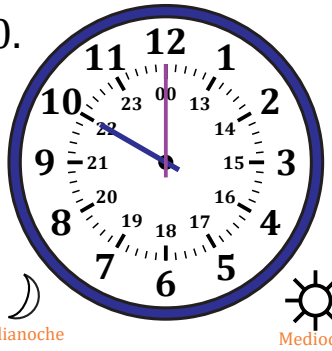

_____

11.
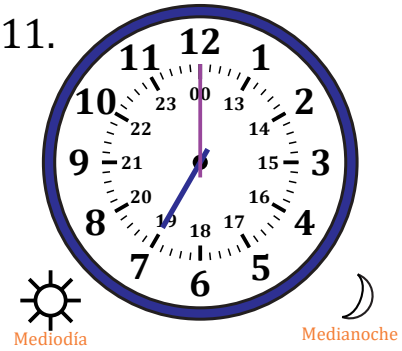

_____

12.
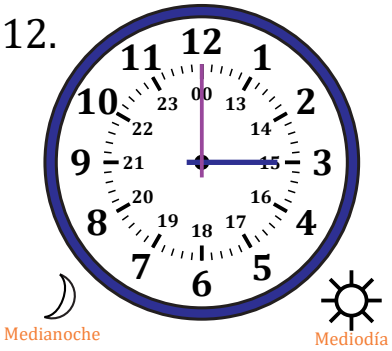

_____

Leer la Hora en Relojes Analógicos (C) Respuestas

Nombre: _____ Fecha: _____

Lea cada hora y escríbala en el espacio debajo del reloj.

1.
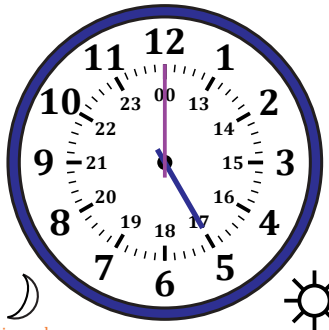

05:00

2.
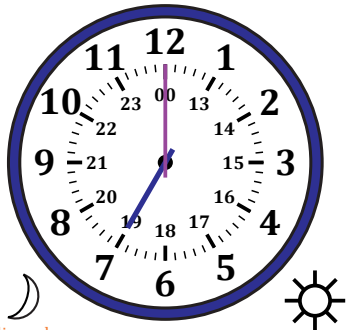

07:00

3.
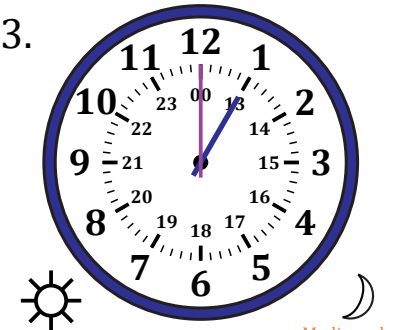

13:00

4.
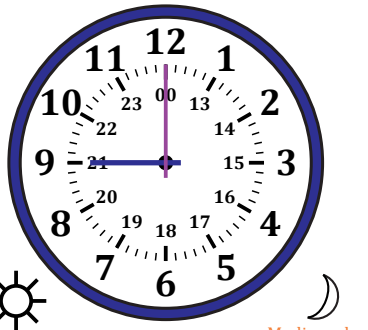

21:00

5.
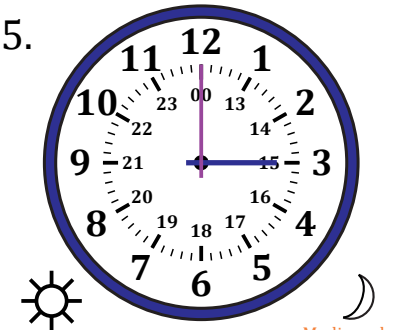

15:00

6.
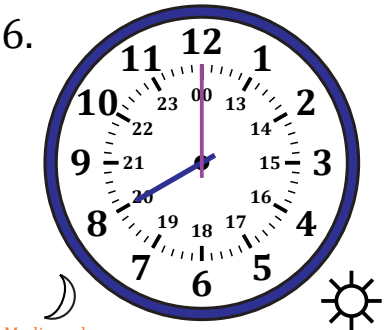

08:00

7.
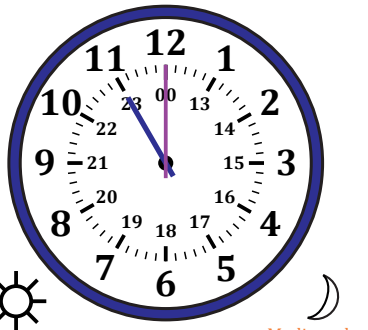

23:00

8.
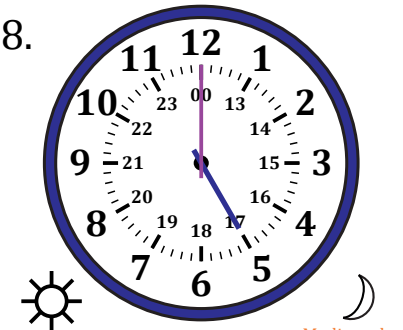

17:00

9.
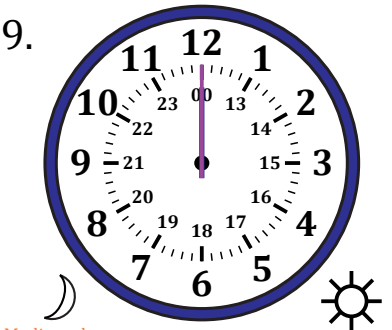

00:00

10.
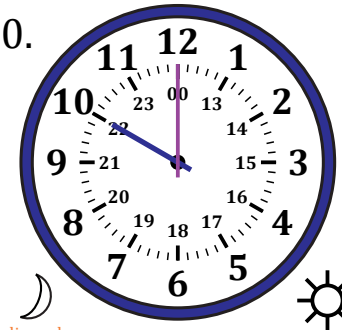

10:00

11.
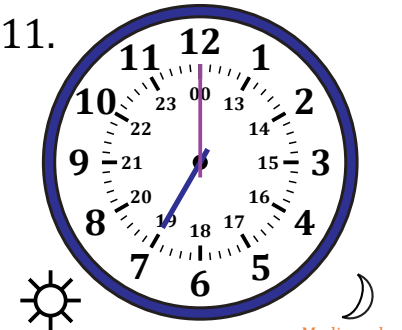

19:00

12.
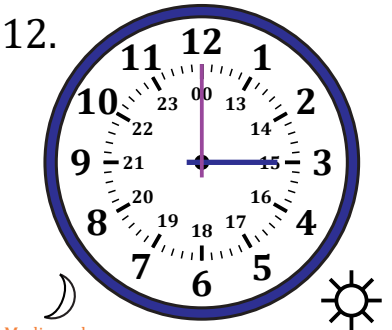

03:00

Leer la Hora en Relojes Analógicos (D)

Nombre: _____ Fecha: _____

Lea cada hora y escríbala en el espacio debajo del reloj.

1.
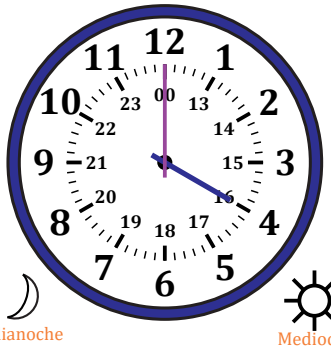

_____

2.
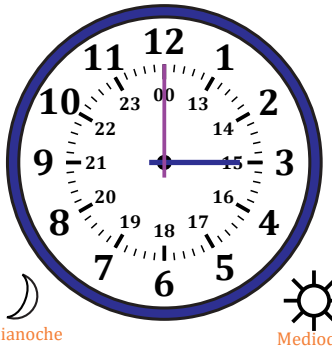

_____

3.
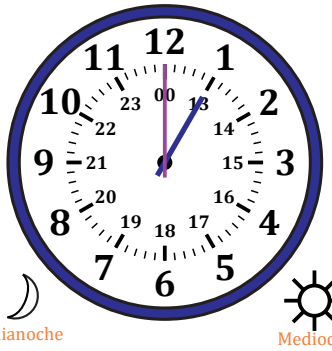

_____

4.
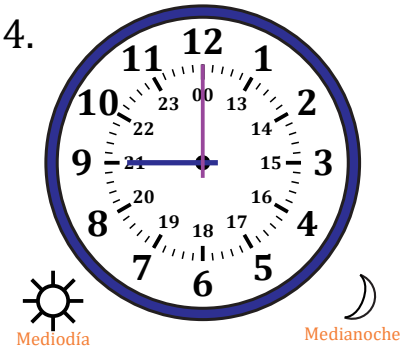

_____

5.
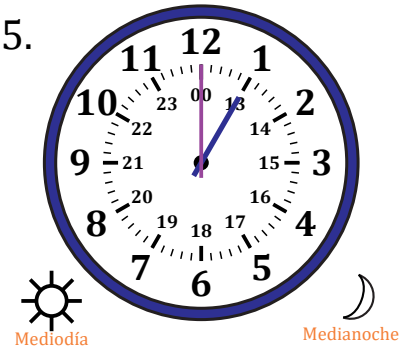

_____

6.
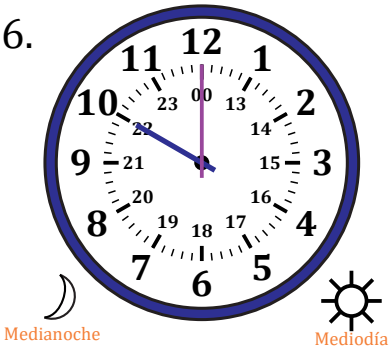

_____

7.
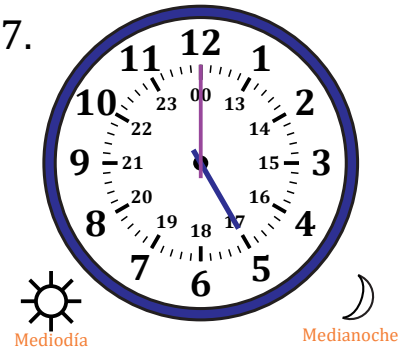

_____

8.
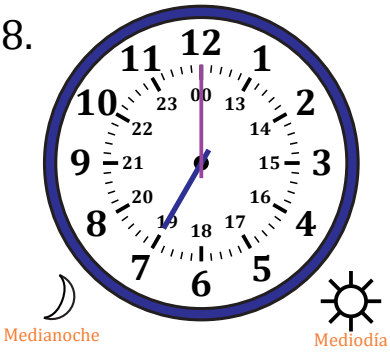

_____

9.
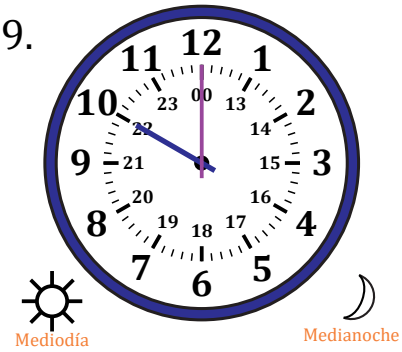

_____

10.
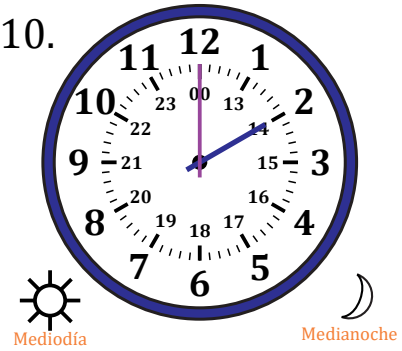

_____

11.
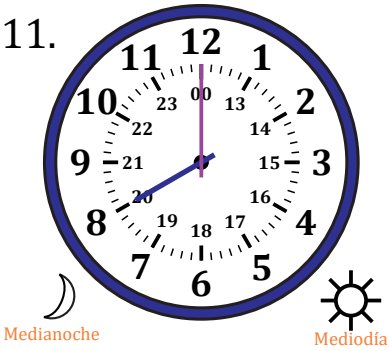

_____

12.
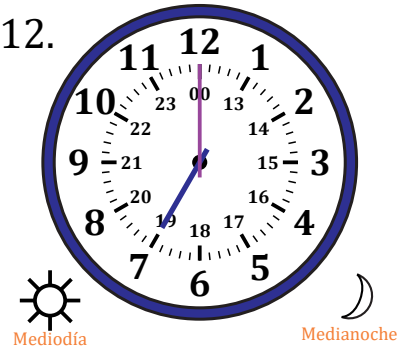

_____

Leer la Hora en Relojes Analógicos (D) Respuestas

Nombre: _____ Fecha: _____

Lea cada hora y escríbala en el espacio debajo del reloj.

1.
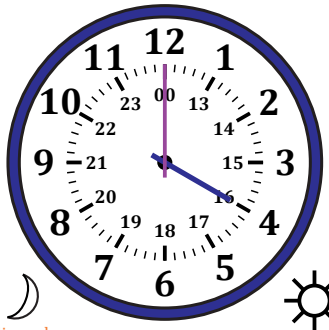

04:00

2.
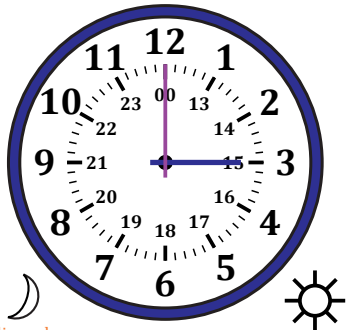

03:00

3.
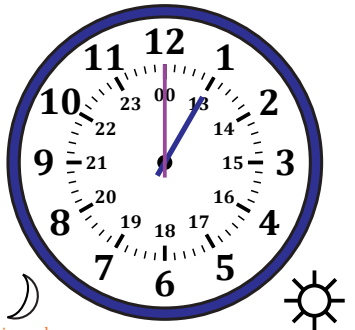

01:00

4.
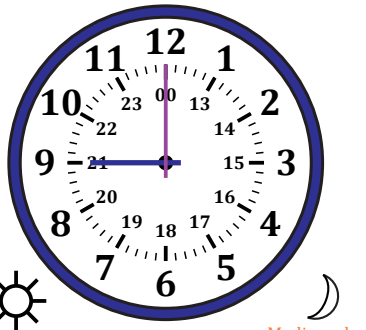

21:00

5.
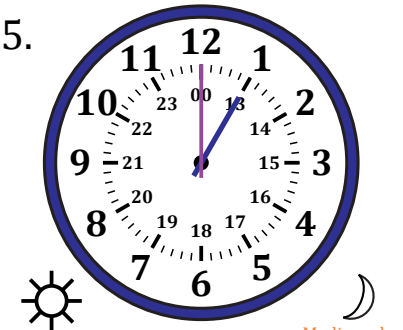

13:00

6.
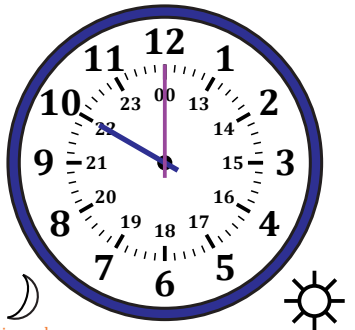

10:00

7.
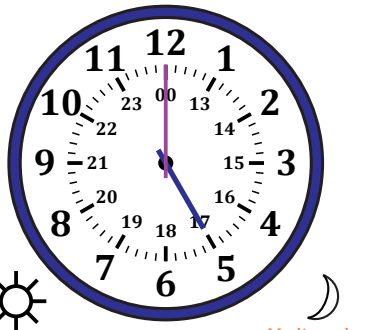

17:00

8.
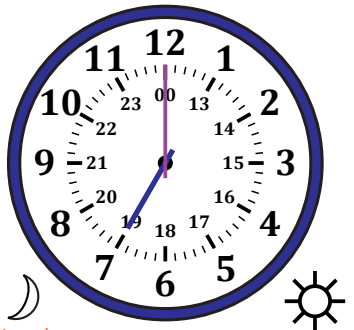

07:00

9.
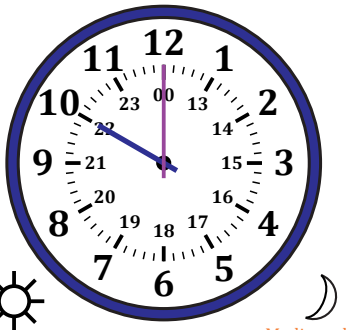

22:00

10.
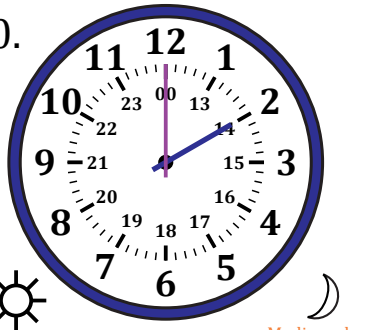

14:00

11.
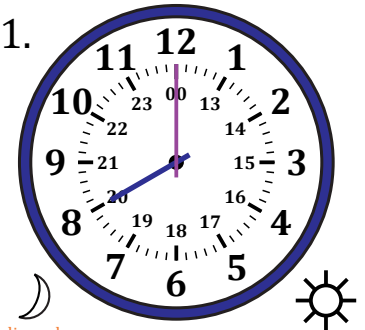

08:00

12.
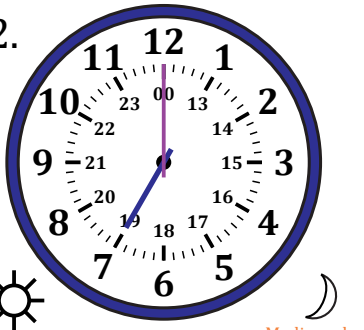

19:00

Leer la Hora en Relojes Analógicos (E)

Nombre: _____ Fecha: _____

Lea cada hora y escríbala en el espacio debajo del reloj.

1.
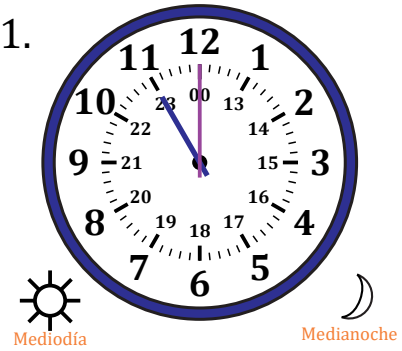

_____

2.
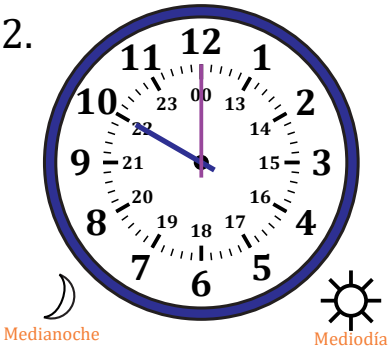

_____

3.
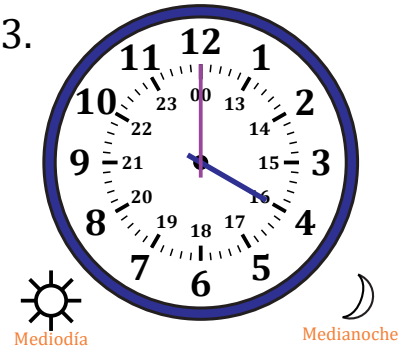

_____

4.
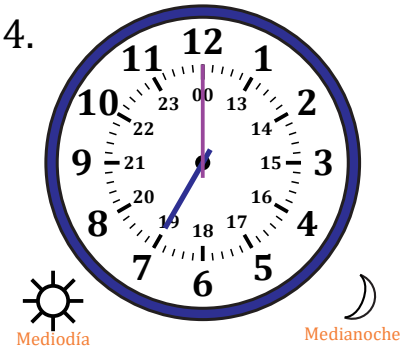

_____

5.
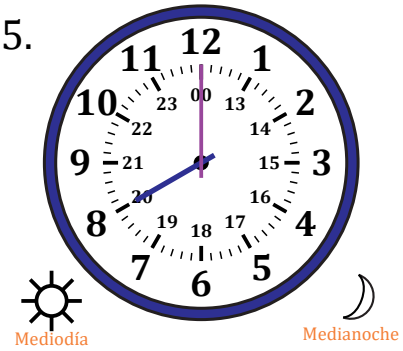

_____

6.
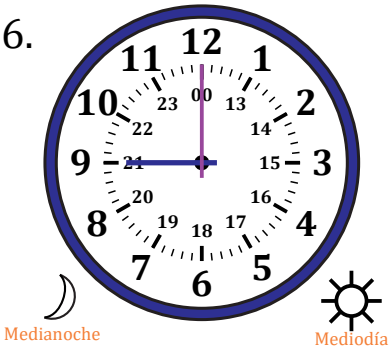

_____

7.
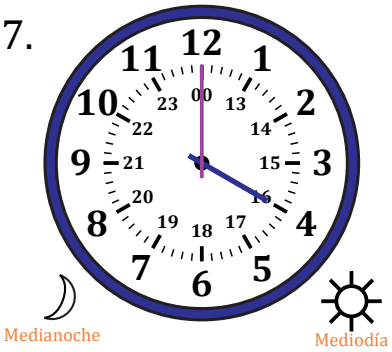

_____

8.
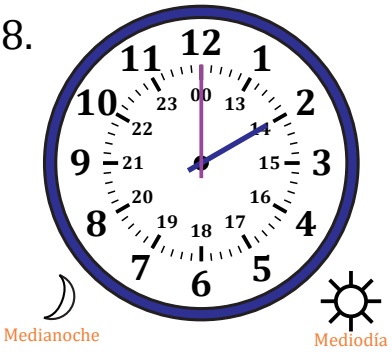

_____

9.
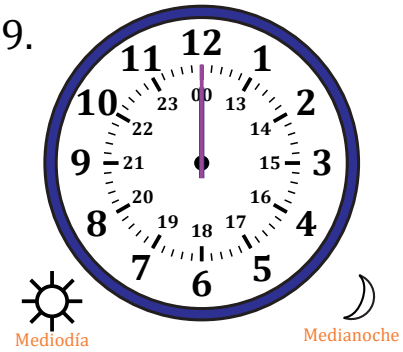

_____

10.
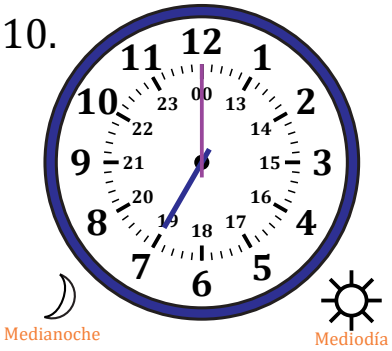

_____

11.
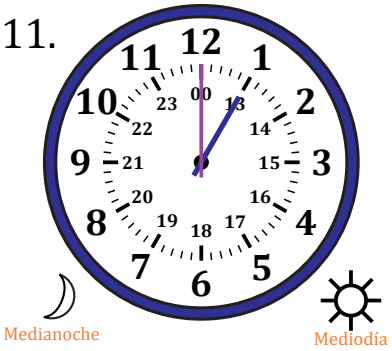

_____

12.
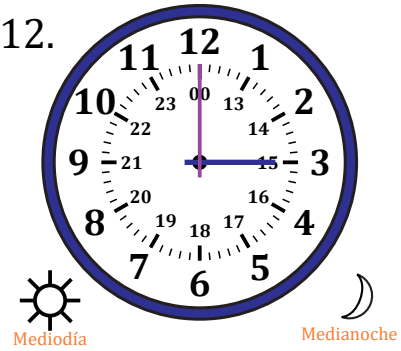

_____

Leer la Hora en Relojes Analógicos (E) Respuestas

Nombre: _____ Fecha: _____

Lea cada hora y escríbala en el espacio debajo del reloj.

1.
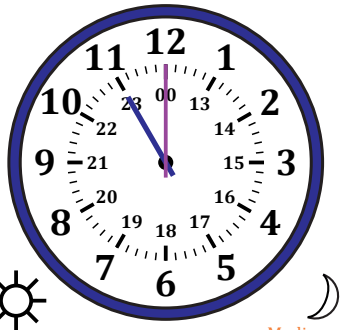

23:00

2.
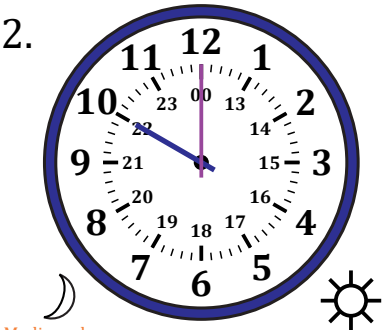

10:00

3.
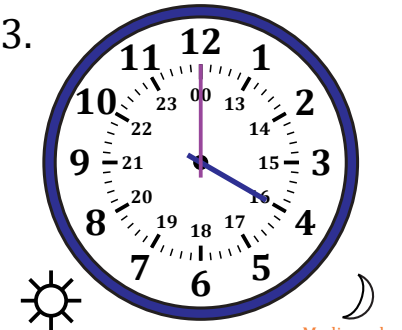

16:00

4.
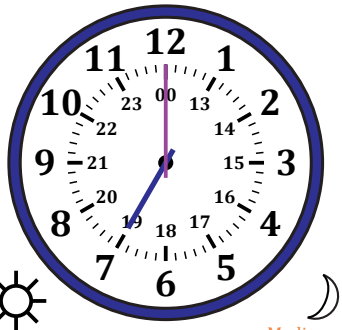

19:00

5.
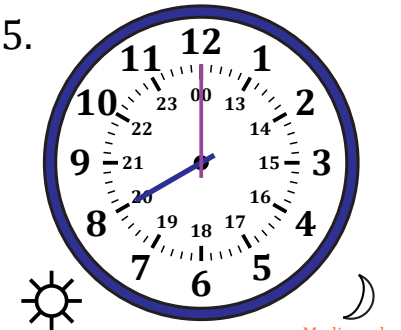

20:00

6.
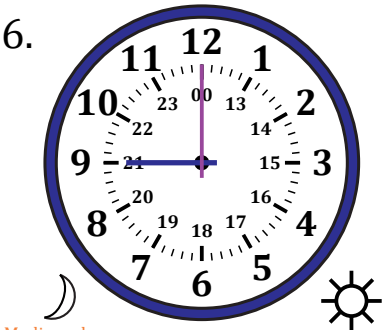

09:00

7.
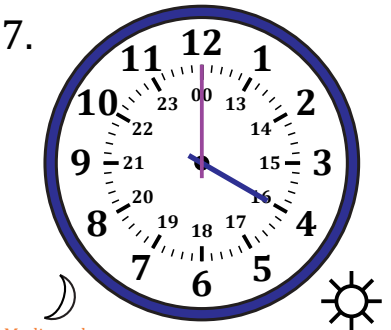

04:00

8.
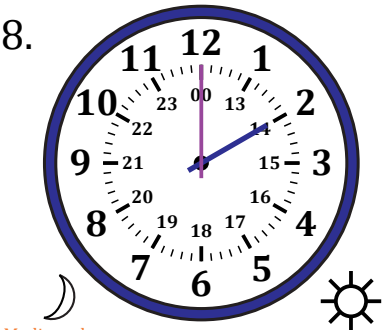

02:00

9.
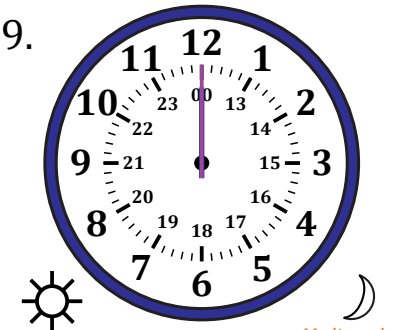

12:00

10.
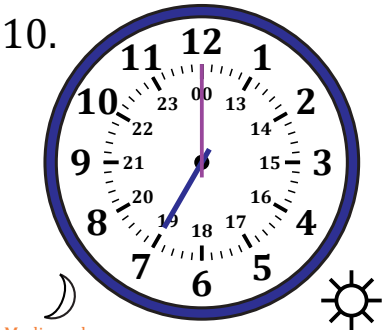

07:00

11.
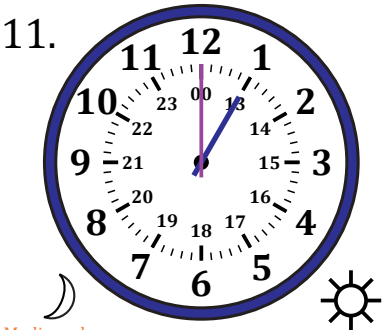

01:00

12.
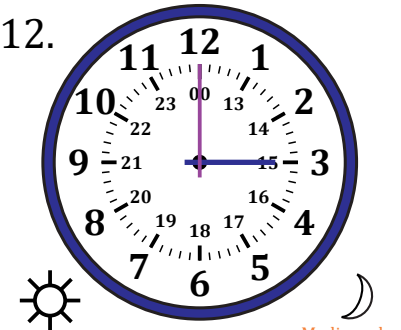

15:00

Leer la Hora en Relojes Analógicos (F)

Nombre: _____ Fecha: _____

Lea cada hora y escríbala en el espacio debajo del reloj.

1.
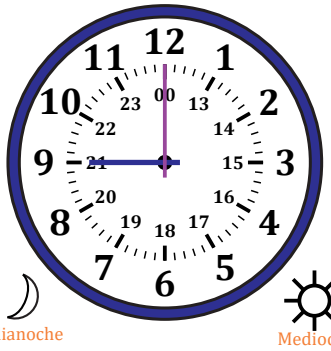

_____

2.
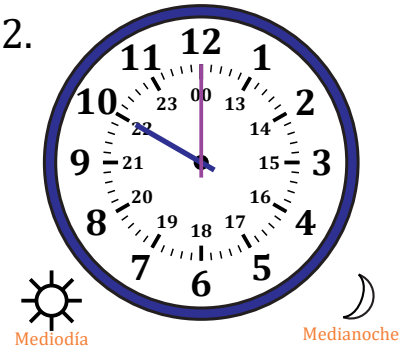

_____

3.
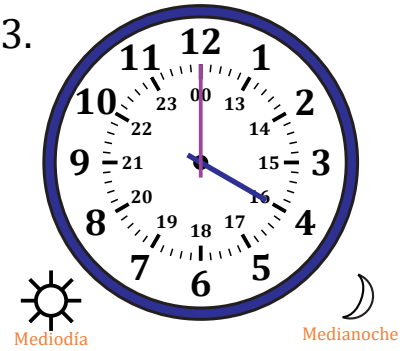

_____

4.
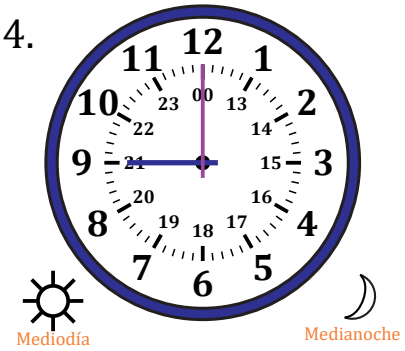

_____

5.
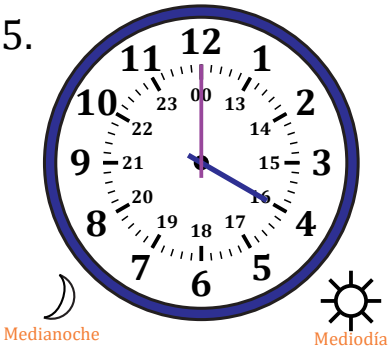

_____

6.
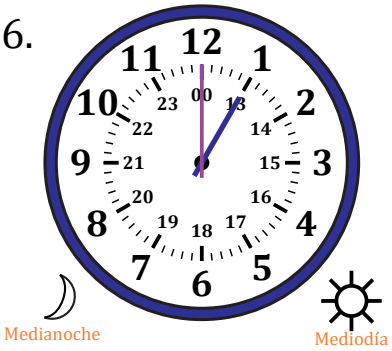

_____

7.
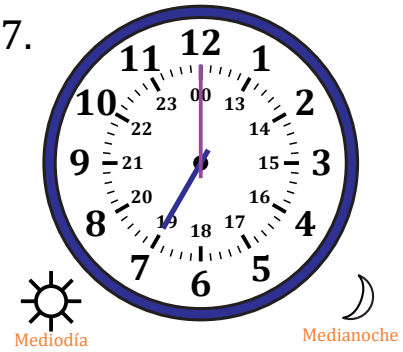

_____

8.
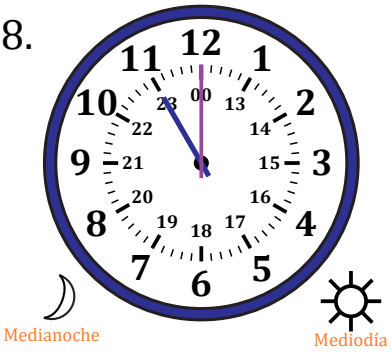

_____

9.
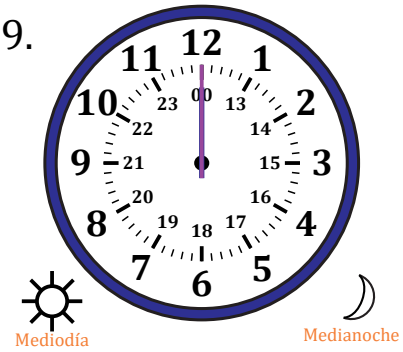

_____

10.
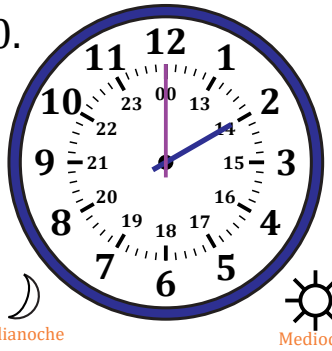

_____

11.
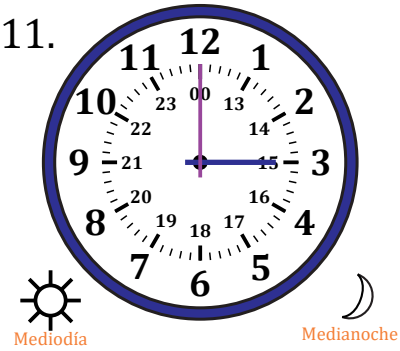

_____

12.
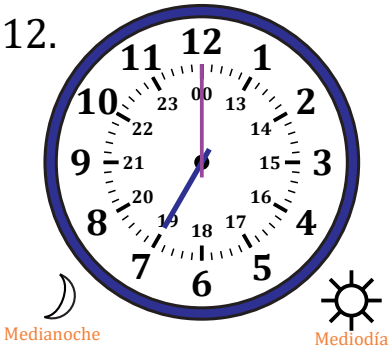

_____

Leer la Hora en Relojes Analógicos (F) Respuestas

Nombre: _____ Fecha: _____

Lea cada hora y escríbala en el espacio debajo del reloj.

1.
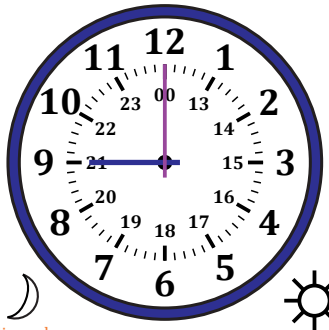

09:00

2.
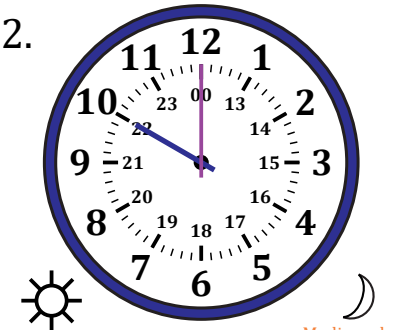

22:00

3.
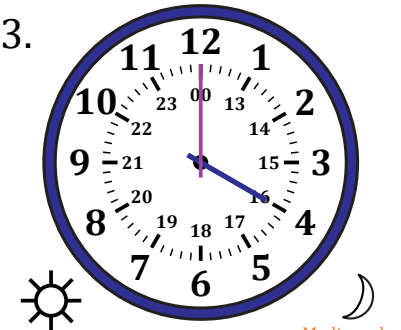

16:00

4.
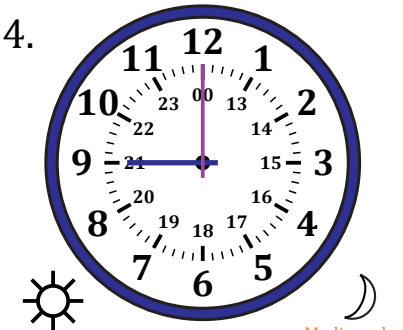

21:00

5.
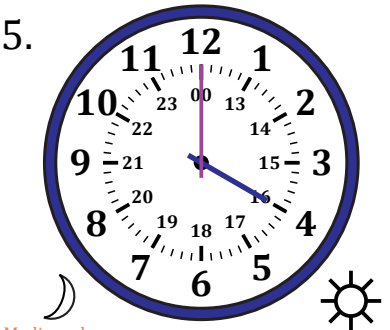

04:00

6.
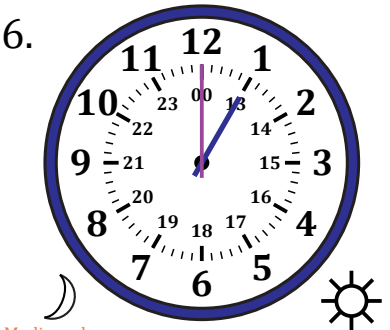

01:00

7.
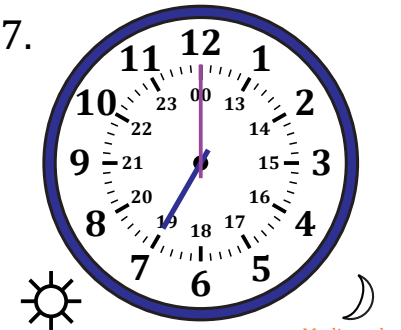

19:00

8.
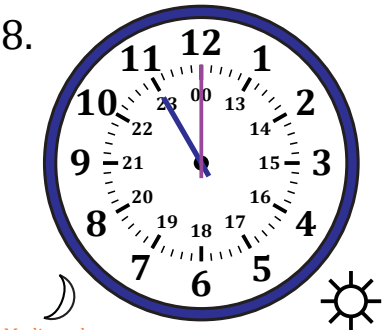

11:00

9.
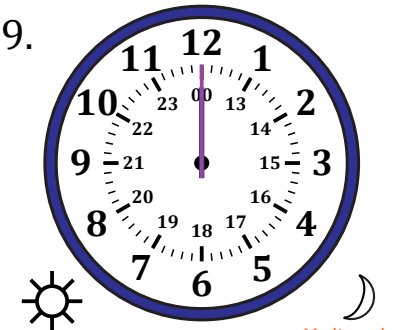

12:00

10.
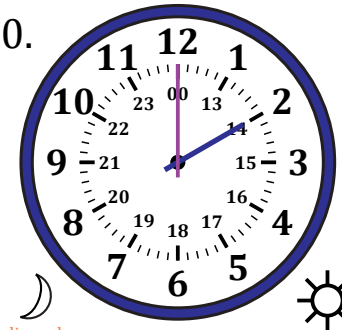

02:00

11.
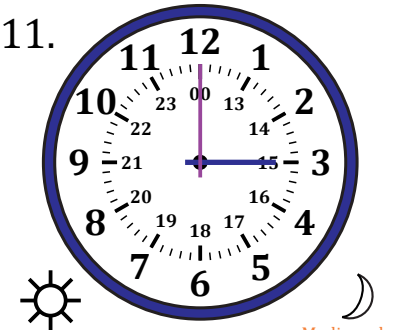

15:00

12.
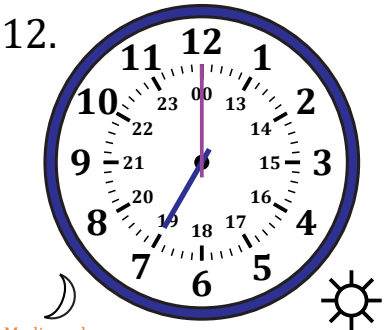

07:00

Leer la Hora en Relojes Analógicos (G)

Nombre: _____ Fecha: _____

Lea cada hora y escríbala en el espacio debajo del reloj.

1.
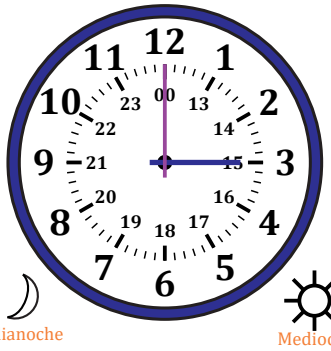

_____

2.
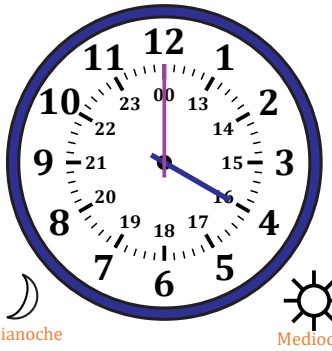

_____

3.
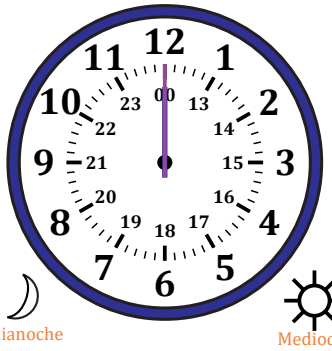

_____

4.
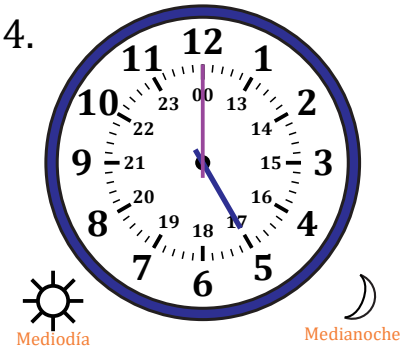

_____

5.
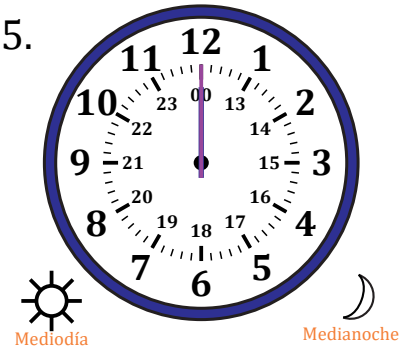

_____

6.
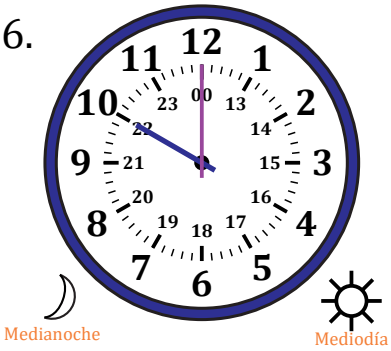

_____

7.
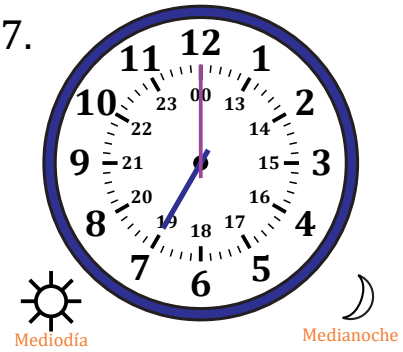

_____

8.
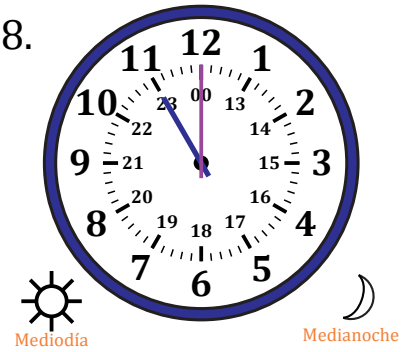

_____

9.
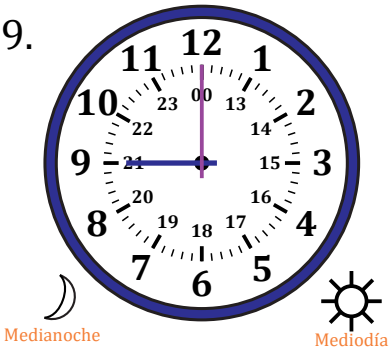

_____

10.
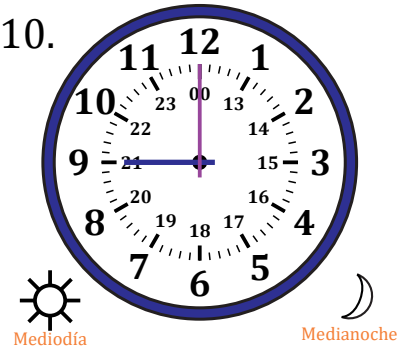

_____

11.
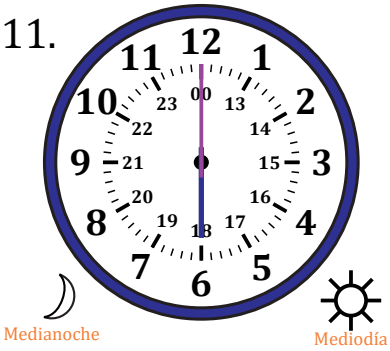

_____

12.
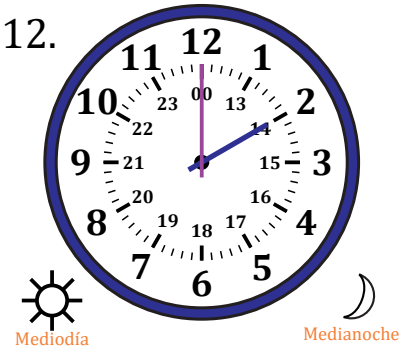

_____

Leer la Hora en Relojes Analógicos (G) Respuestas

Nombre: _____ Fecha: _____

Lea cada hora y escríbala en el espacio debajo del reloj.

1. 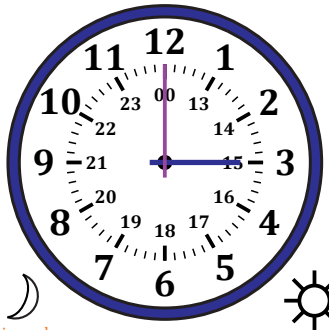

03:00

2. 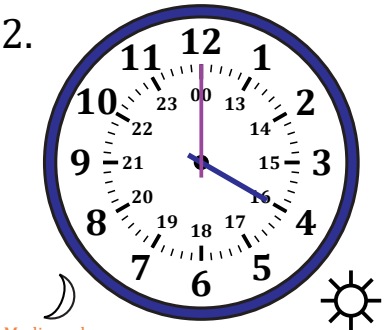

04:00

3. 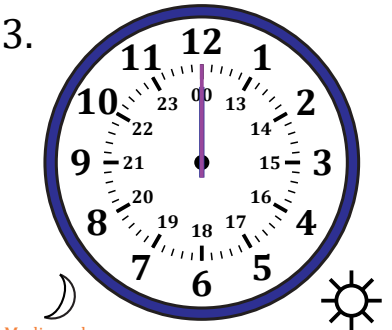

00:00

4. 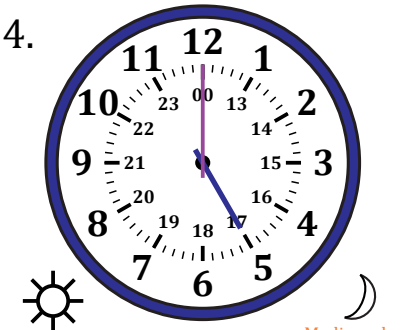

17:00

5. 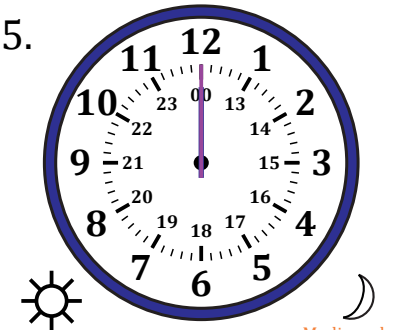

12:00

6. 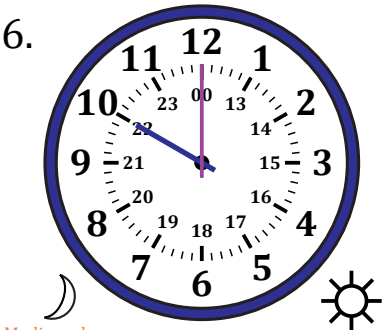

10:00

7. 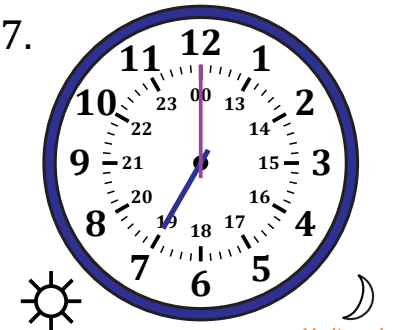

19:00

8. 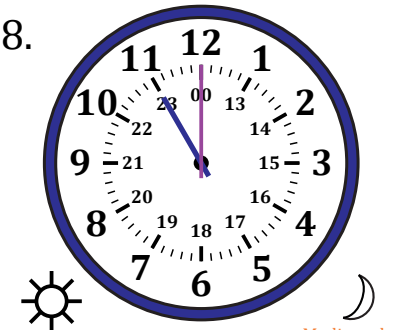

23:00

9. 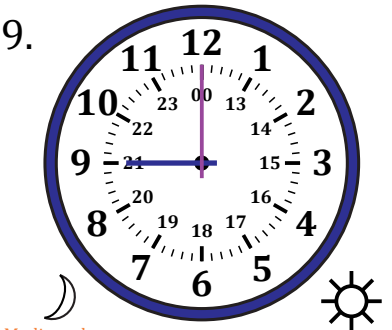

09:00

10. 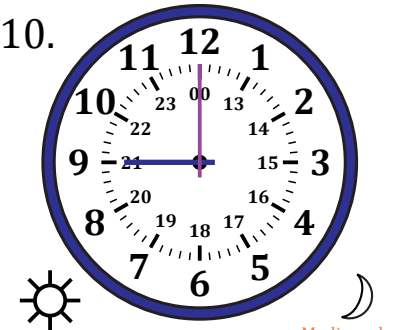

21:00

11. 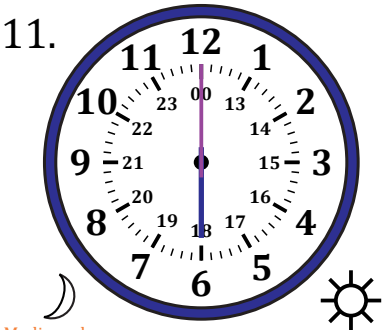

06:00

12. 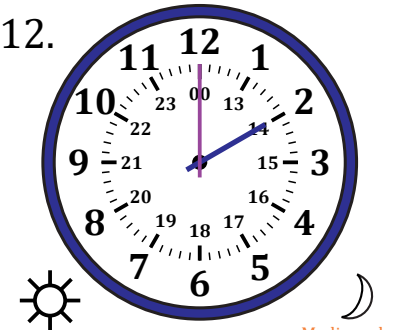

14:00

Leer la Hora en Relojes Analógicos (H)

Nombre: _____ Fecha: _____

Lea cada hora y escríbala en el espacio debajo del reloj.

1.
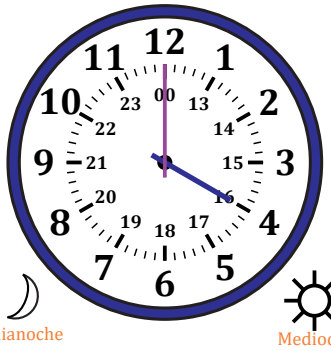

_____

2.
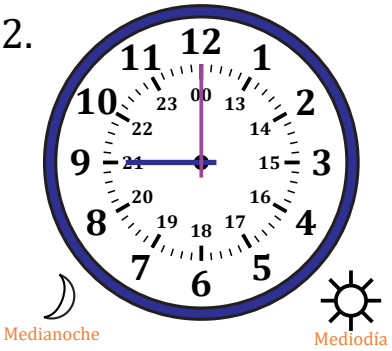

_____

3.
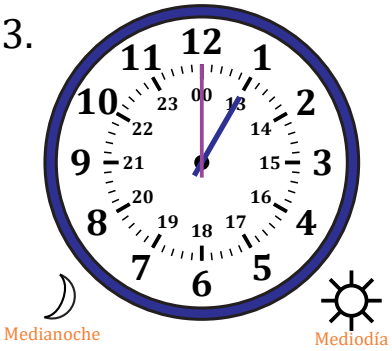

_____

4.
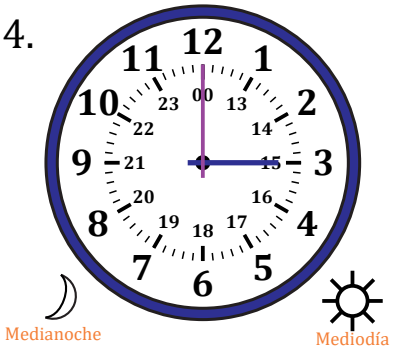

_____

5.
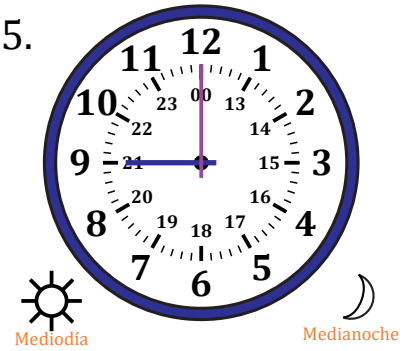

_____

6.
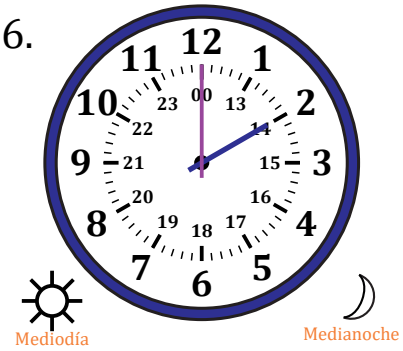

_____

7.
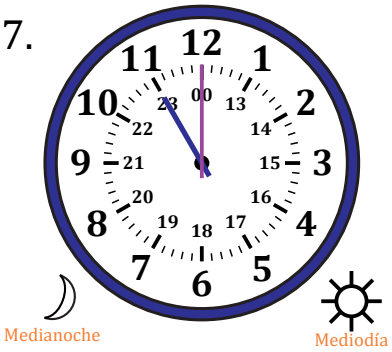

_____

8.
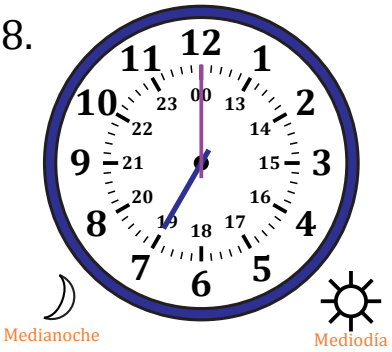

_____

9.
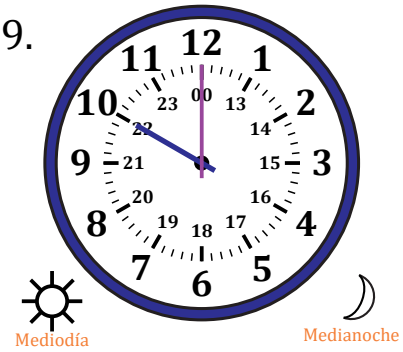

_____

10.
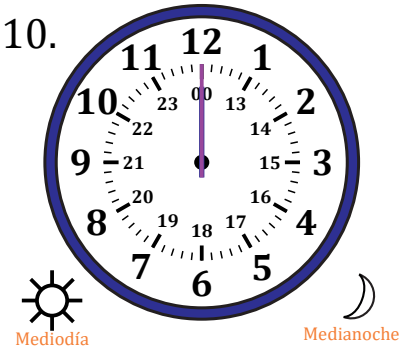

_____

11.
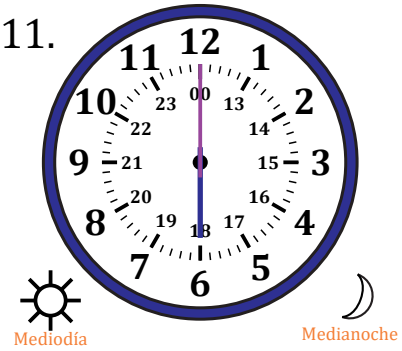

_____

12.
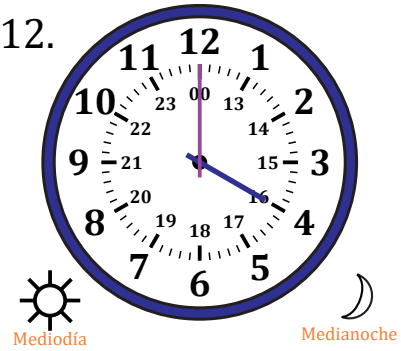

_____

Leer la Hora en Relojes Analógicos (H) Respuestas

Nombre: _____ Fecha: _____

Lea cada hora y escríbala en el espacio debajo del reloj.

1.
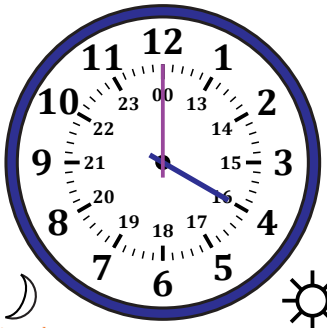

04:00

2.
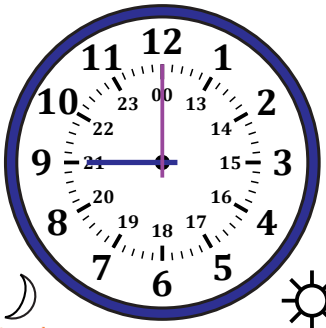

09:00

3.
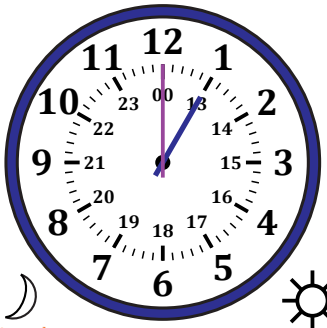

01:00

4.
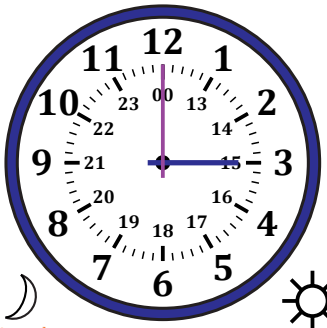

03:00

5.
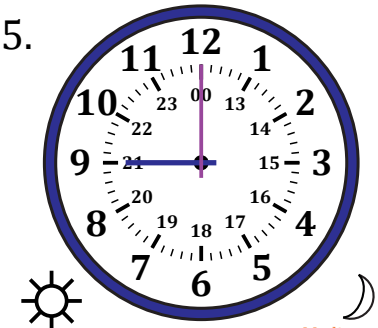

21:00

6.
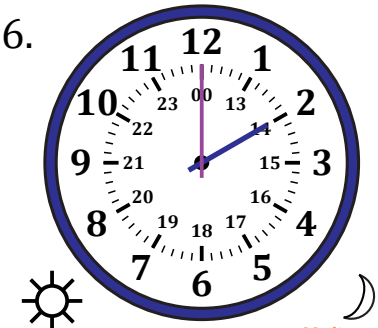

14:00

7.
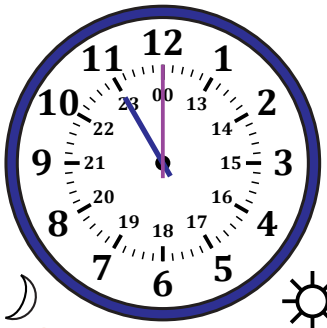

11:00

8.
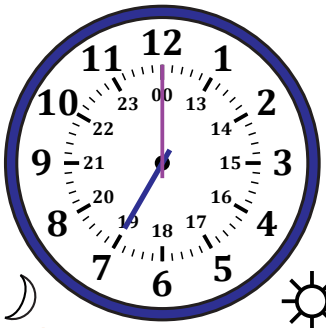

07:00

9.
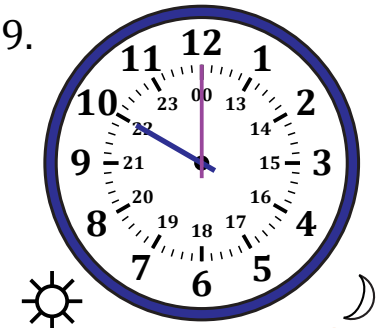

22:00

10.
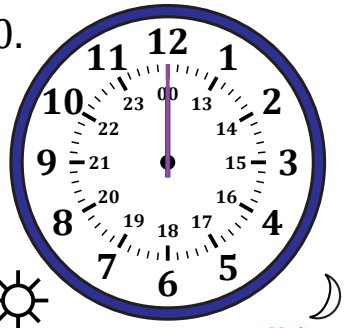

12:00

11.
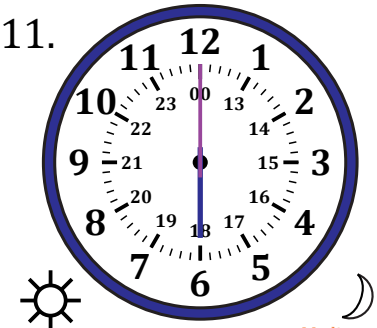

18:00

12.
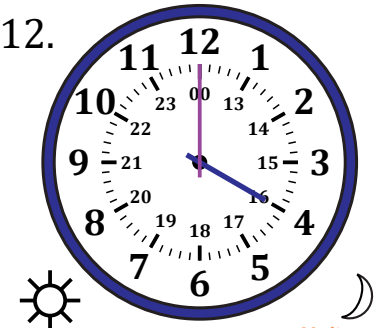

16:00

Leer la Hora en Relojes Analógicos (I)

Nombre: _____ Fecha: _____

Lea cada hora y escríbala en el espacio debajo del reloj.

1.
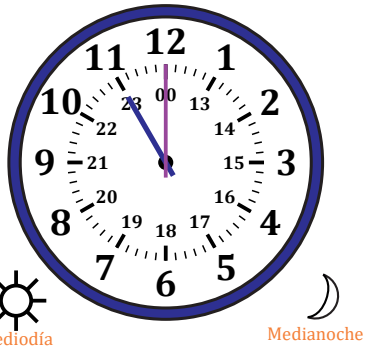

_____

2.
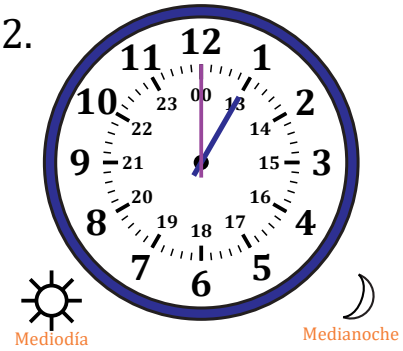

_____

3.
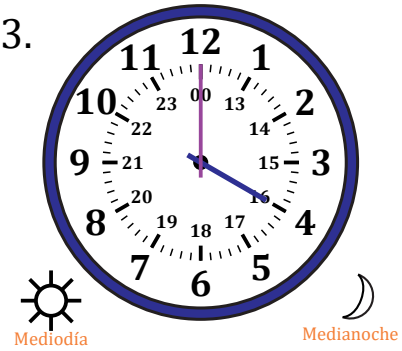

_____

4.
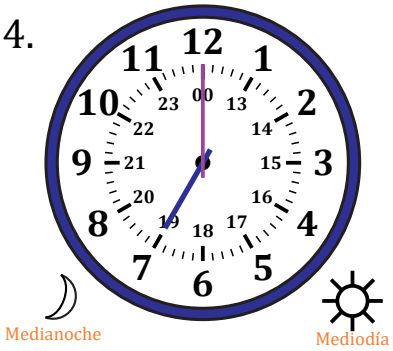

_____

5.
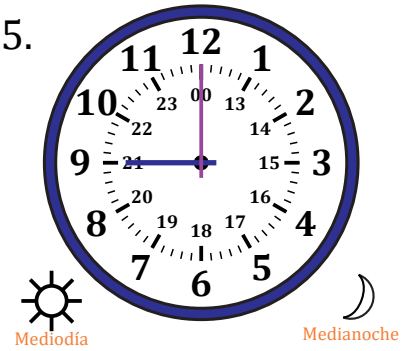

_____

6.
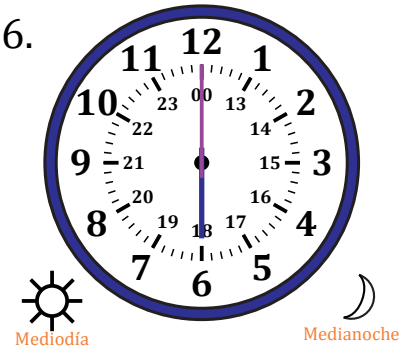

_____

7.
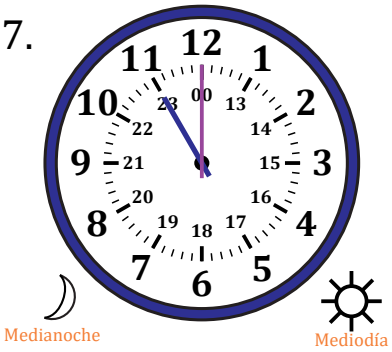

_____

8.
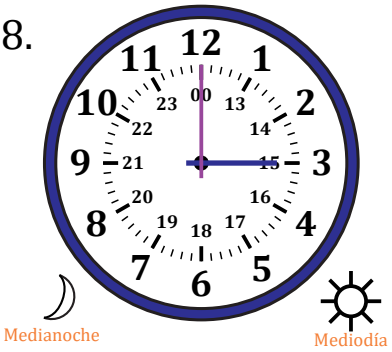

_____

9.
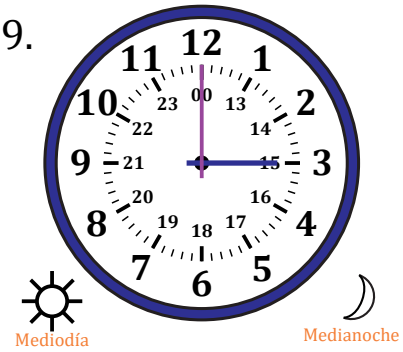

_____

10.
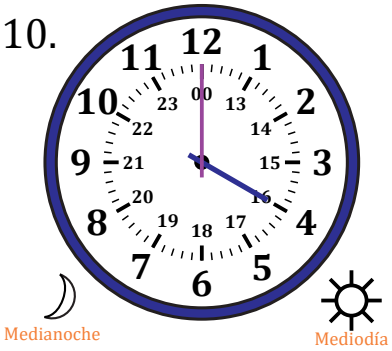

_____

11.
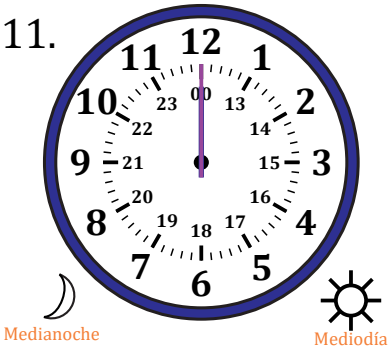

_____

12.
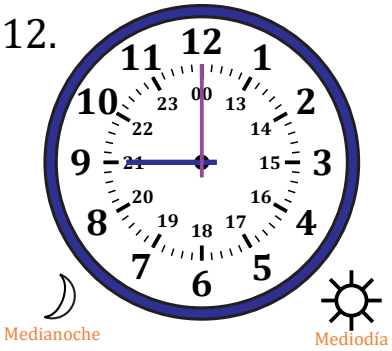

_____

Leer la Hora en Relojes Analógicos (I) Respuestas

Nombre: _____ Fecha: _____

Lea cada hora y escríbala en el espacio debajo del reloj.

1. 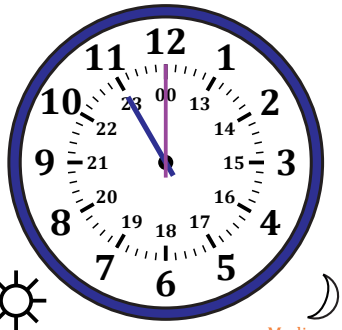

23:00

2. 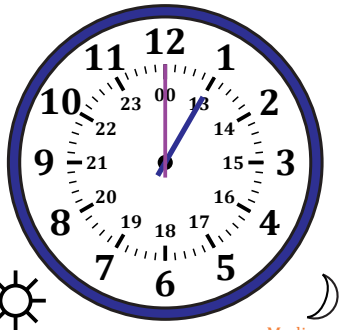

13:00

3. 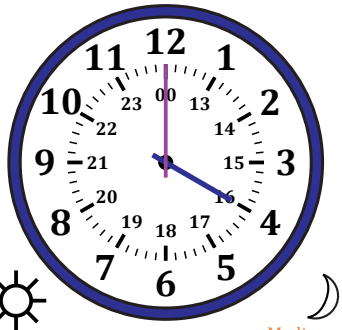

16:00

4. 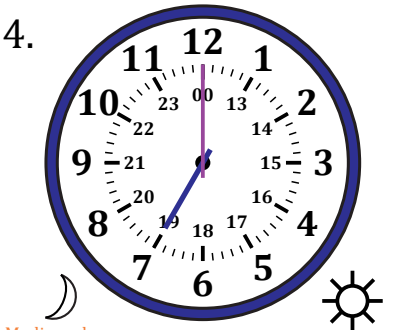

07:00

5. 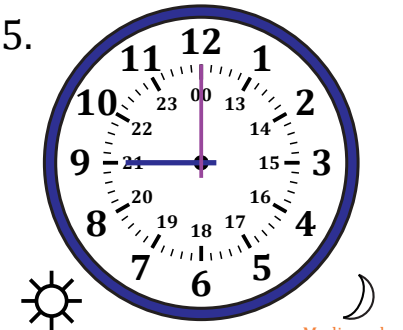

21:00

6. 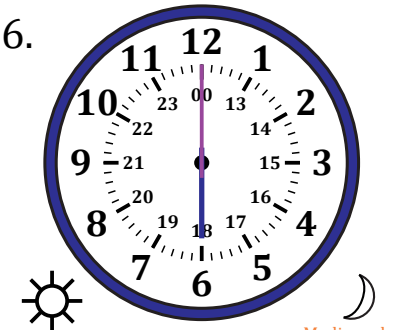

18:00

7. 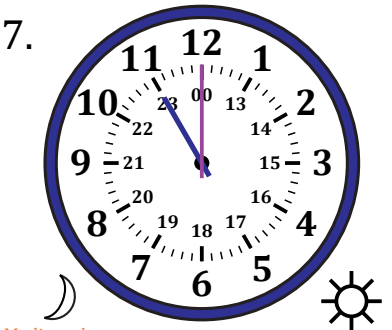

11:00

8. 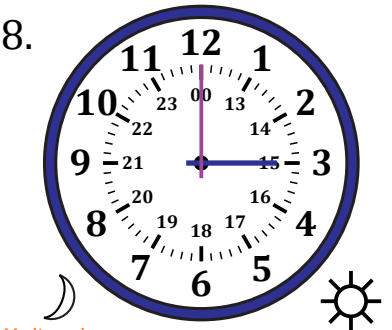

03:00

9. 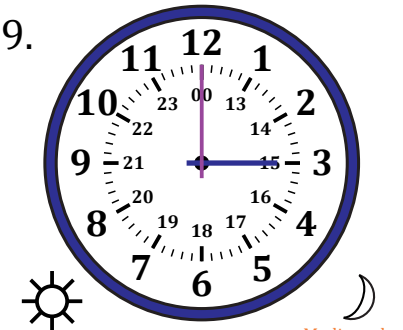

15:00

10. 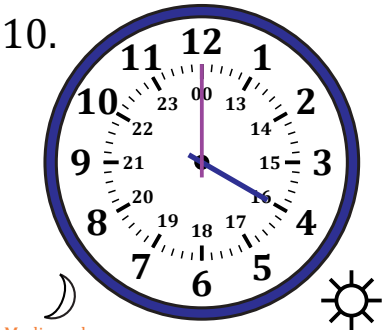

04:00

11. 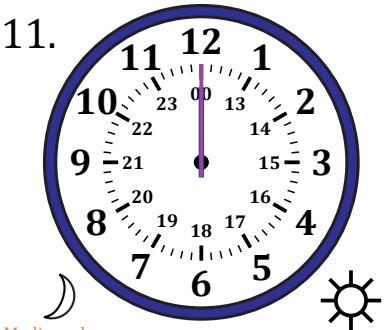

00:00

12. 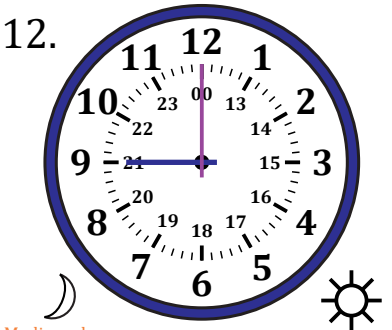

09:00

Leer la Hora en Relojes Analógicos (J)

Nombre: _____ Fecha: _____

Lea cada hora y escríbala en el espacio debajo del reloj.

1.
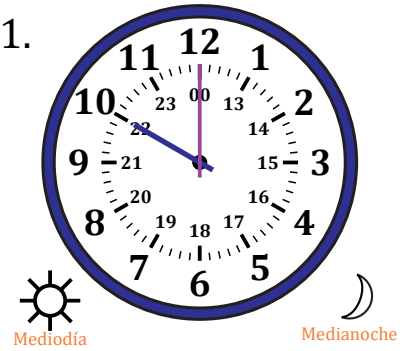

_____

2.
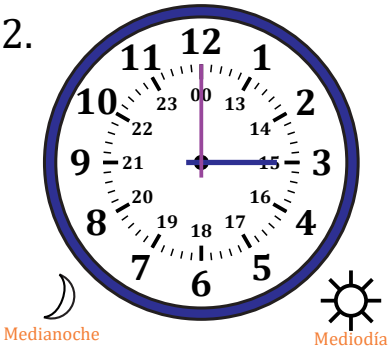

_____

3.
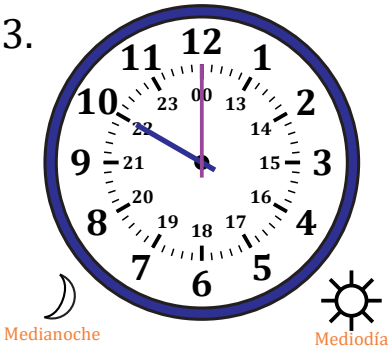

_____

4.
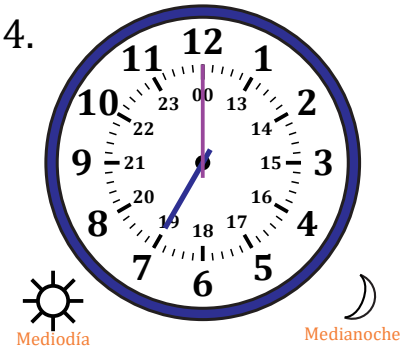

_____

5.
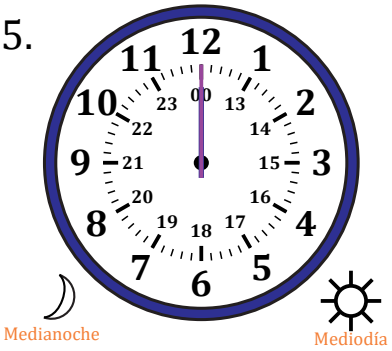

_____

6.
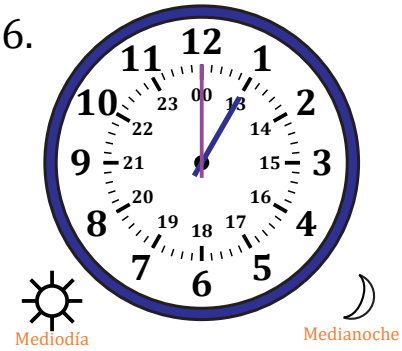

_____

7.
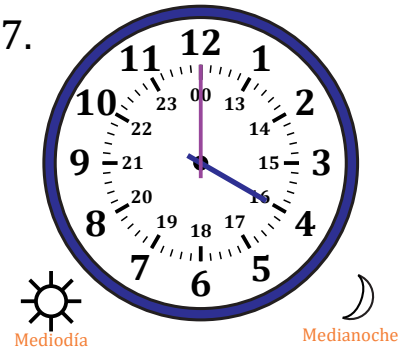

_____

8.
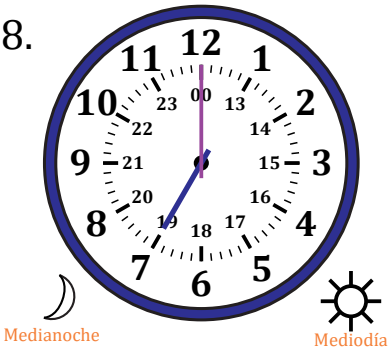

_____

9.
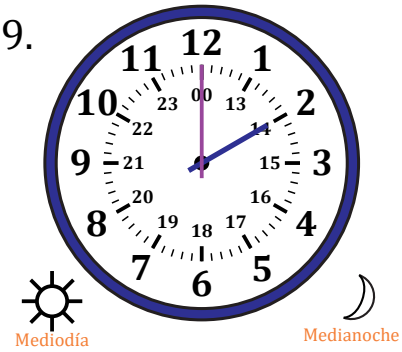

_____

10.
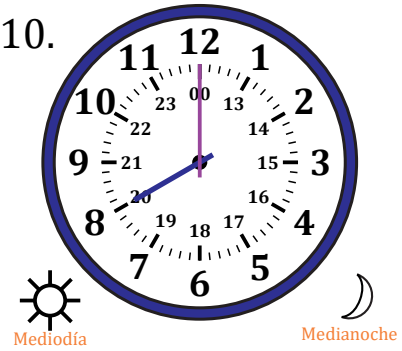

_____

11.
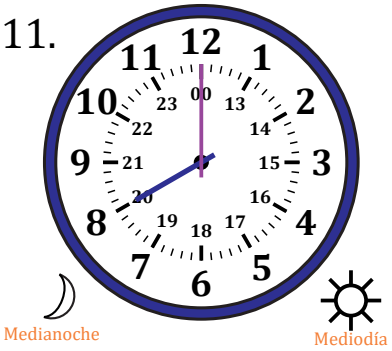

_____

12.
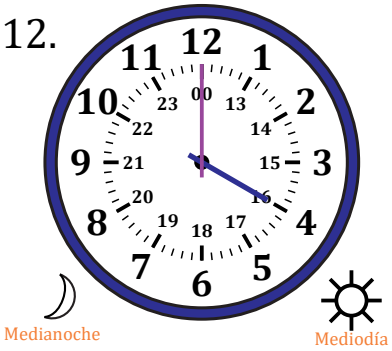

_____

Leer la Hora en Relojes Analógicos (J) Respuestas

Nombre: _____ Fecha: _____

Lea cada hora y escríbala en el espacio debajo del reloj.

1. 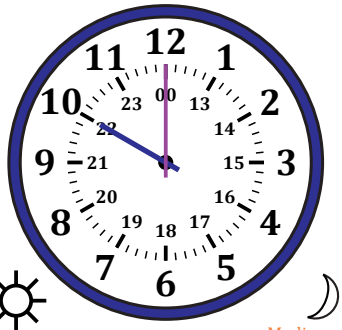

22:00

2. 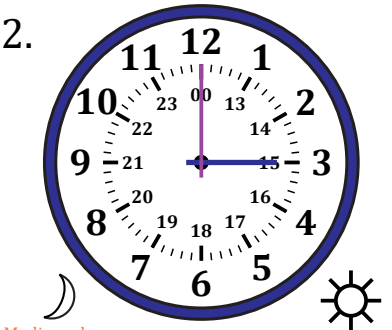

03:00

3. 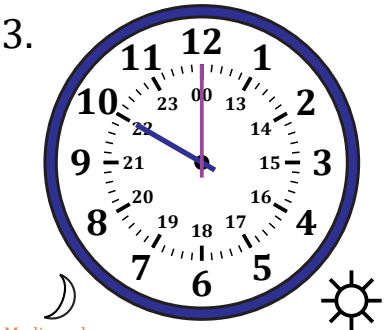

10:00

4. 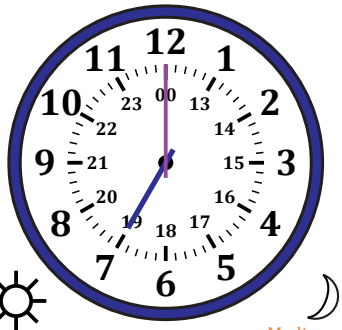

19:00

5. 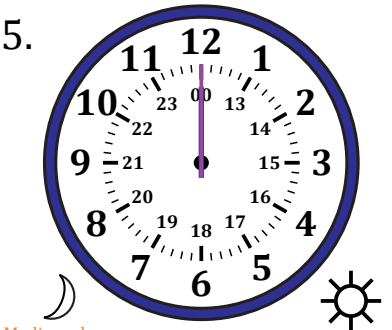

00:00

6. 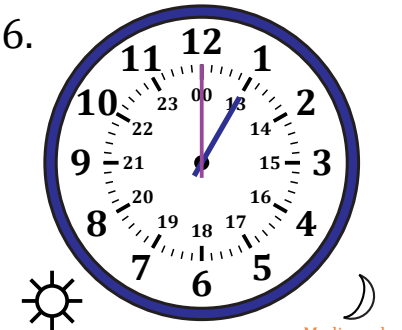

13:00

7. 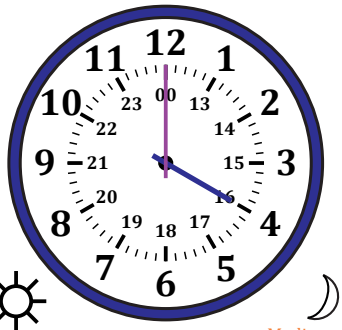

16:00

8. 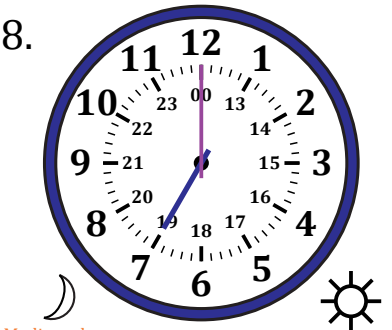

07:00

9. 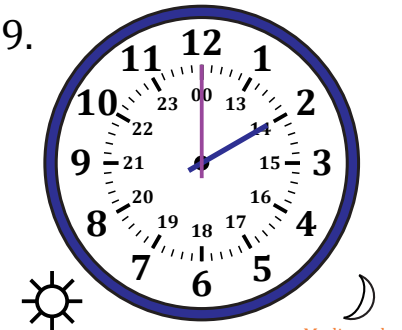

14:00

10. 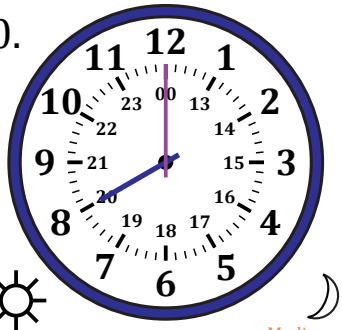

20:00

11. 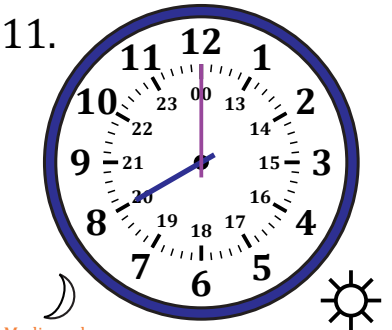

08:00

12. 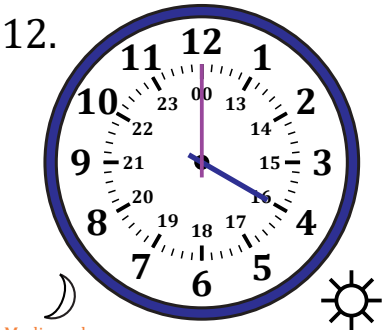

04:00