Leer la Hora en Relojes Analógicos (I)

Nombre: _____ Fecha: _____

Lea cada hora y escríbala en el espacio debajo del reloj.

1.
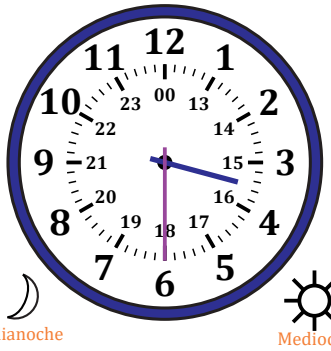

_____

2.
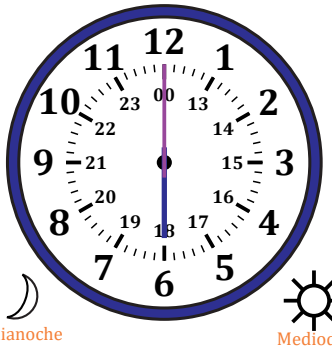

_____

3.
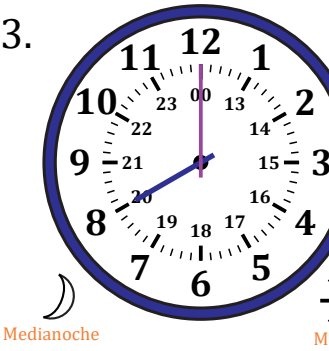

_____

4.
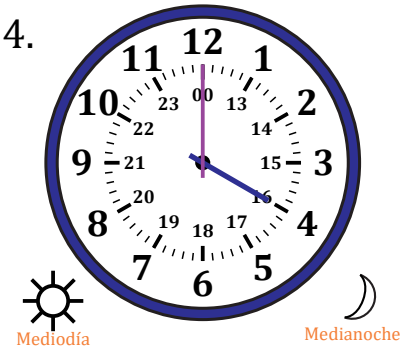

_____

5.
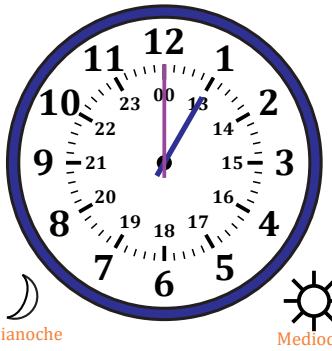

_____

6.
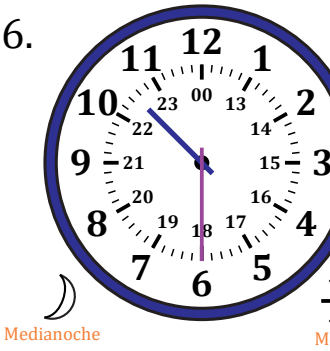

_____

7.
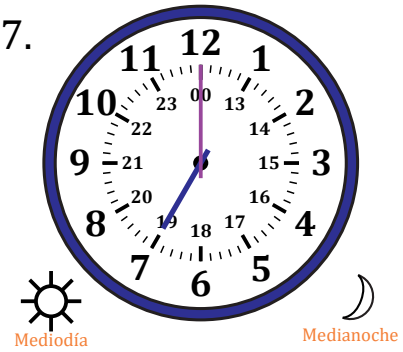

_____

8.
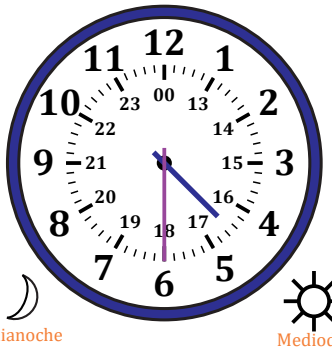

_____

9.
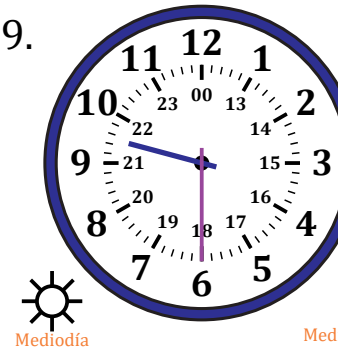

_____

10.
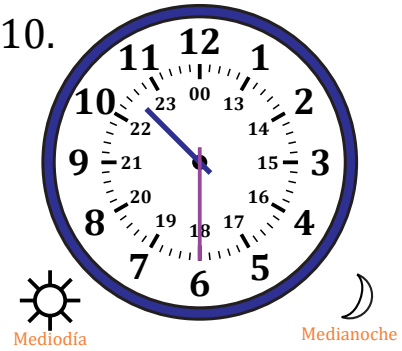

_____

11.
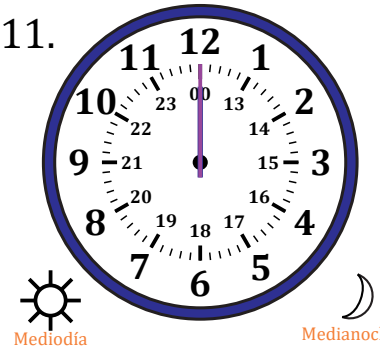

_____

12.
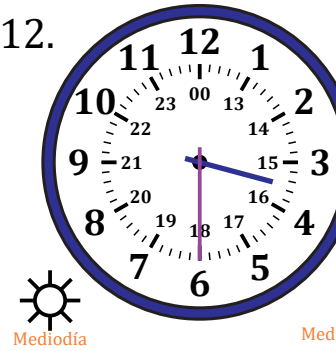

_____

Leer la Hora en Relojes Analógicos (I) Respuestas

Nombre: _____ Fecha: _____

Lea cada hora y escríbala en el espacio debajo del reloj.

1.
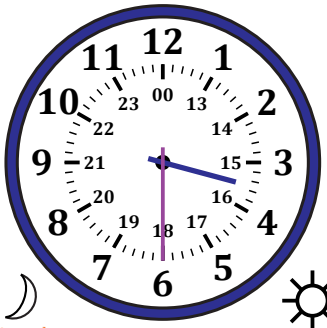

03:30

2.
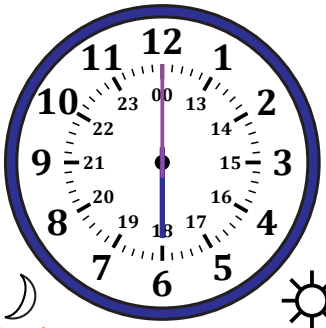

06:00

3.
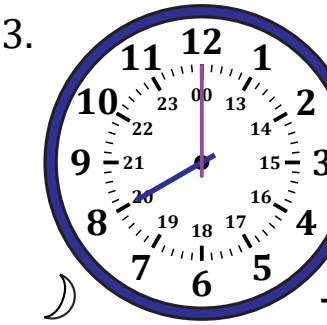

08:00

4.
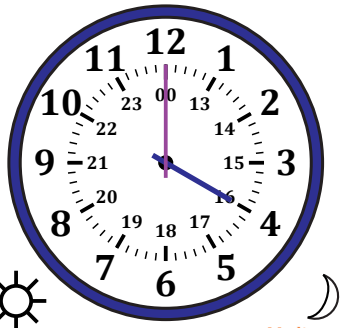

16:00

5.
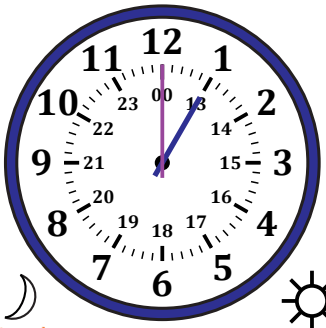

01:00

6.
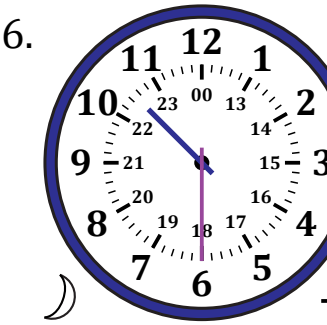

10:30

7.
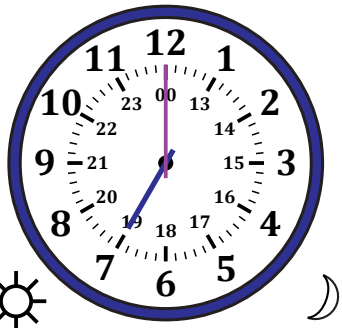

19:00

8.
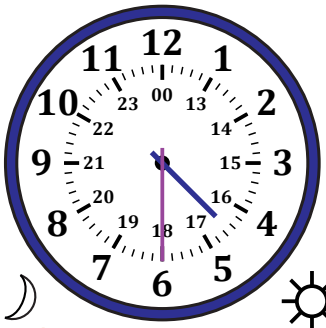

04:30

9.
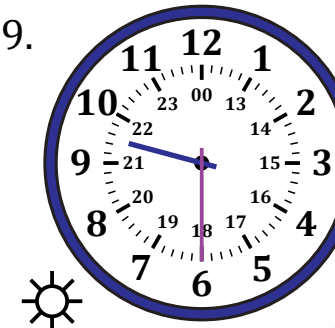

21:30

10.
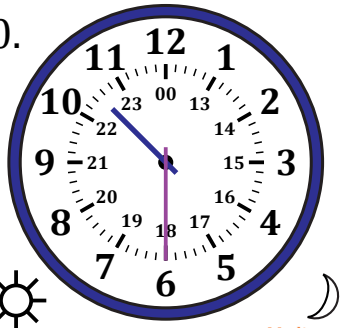

22:30

11.
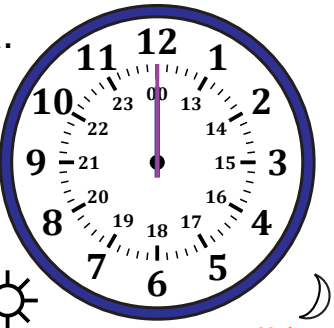

12:00

12.
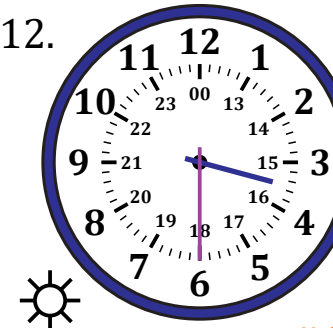

15:30