Leer la Hora en Relojes Analógicos (A)

Nombre: _____ Fecha: _____

Lea cada hora y escríbala en el espacio debajo del reloj.

1.
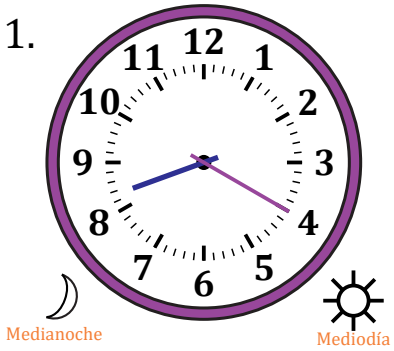

_____

2.
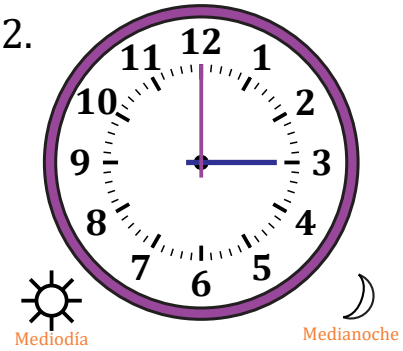

_____

3.
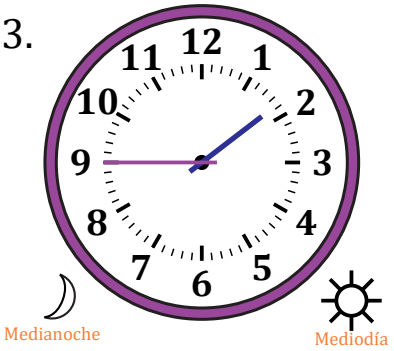

_____

4.
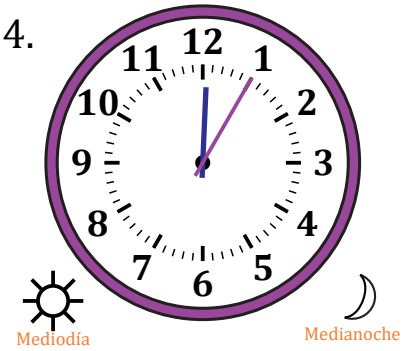

_____

5.
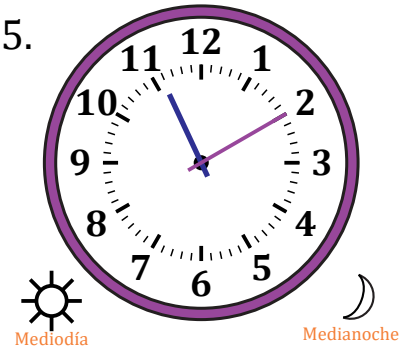

_____

6.
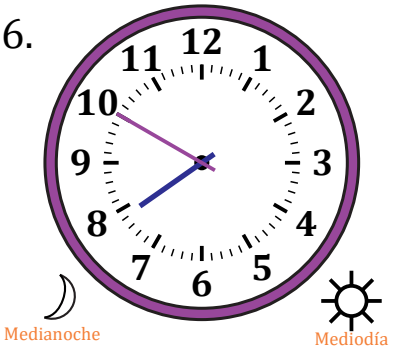

_____

7.
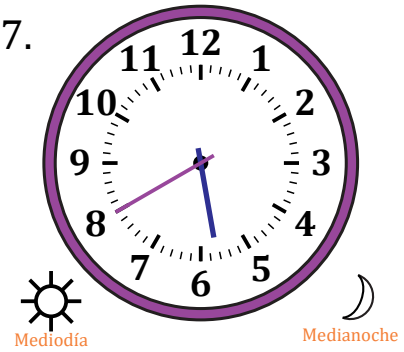

_____

8.
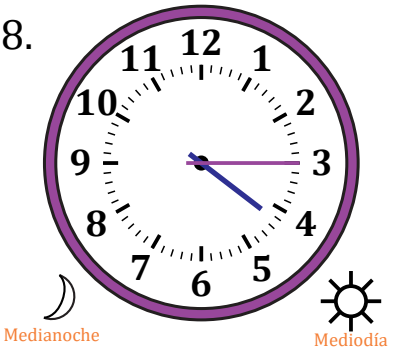

_____

9.
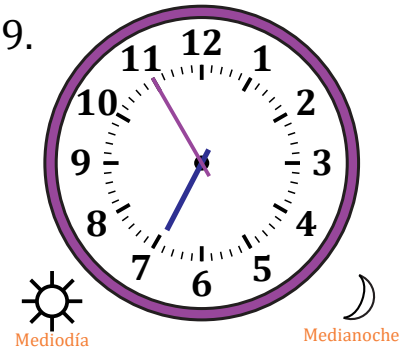

_____

10.
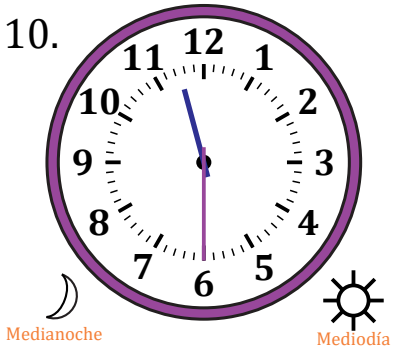

_____

11.
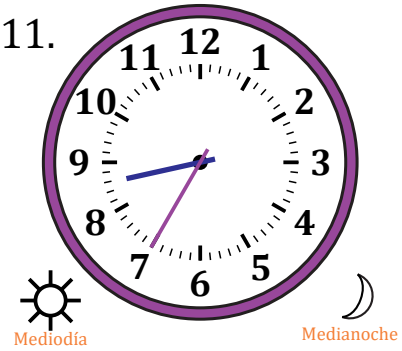

_____

12.
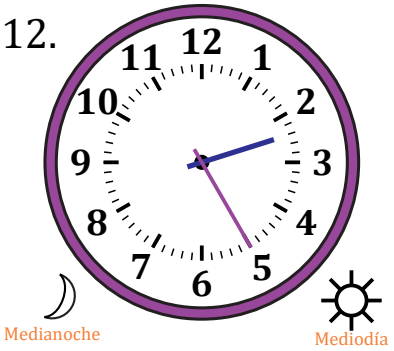

_____

Leer la Hora en Relojes Analógicos (A) Respuestas

Nombre: _____ Fecha: _____

Lea cada hora y escríbala en el espacio debajo del reloj.

1. 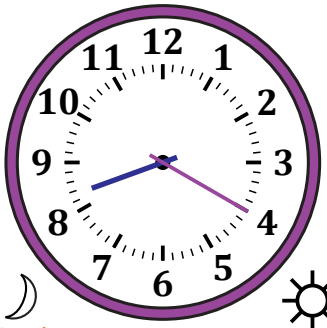

8:20 AM

2. 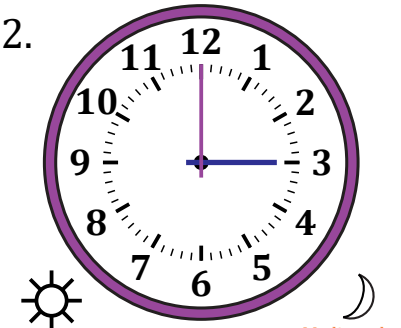

3:00 PM

3. 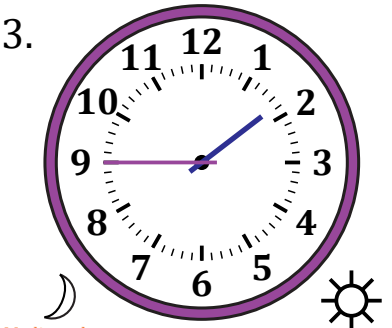

1:45 AM

4. 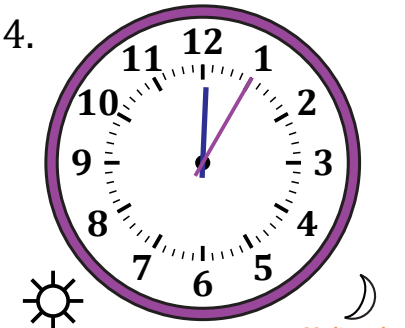

12:05 PM

5. 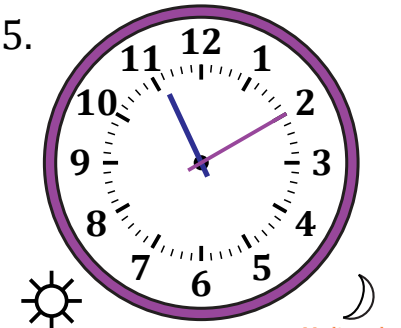

11:10 PM

6. 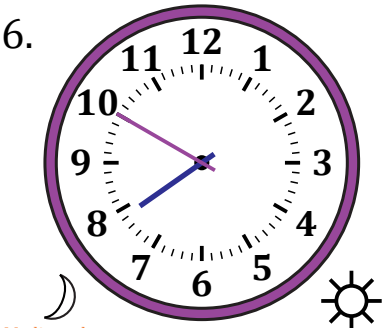

7:50 AM

7. 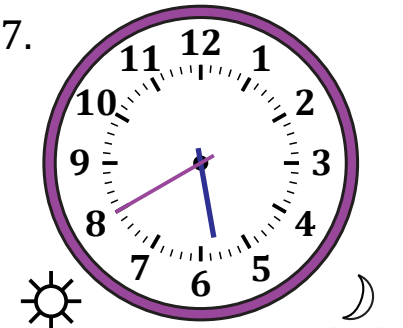

5:40 PM

8. 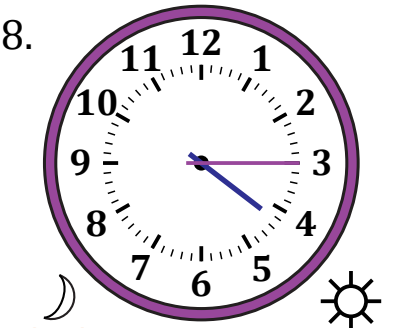

4:15 AM

9. 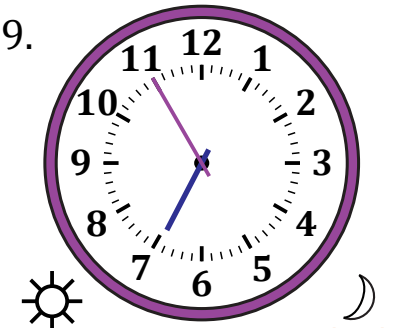

6:55 PM

10. 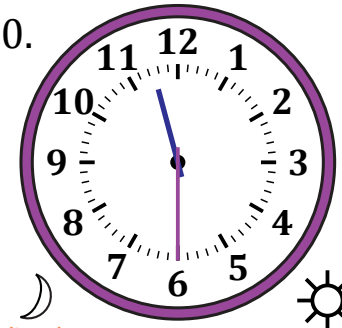

11:30 AM

11. 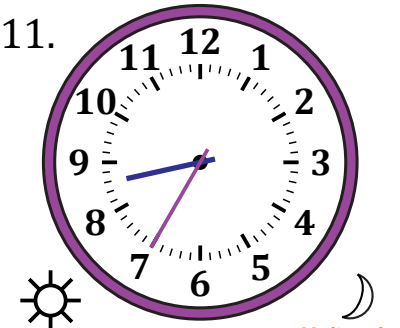

8:35 PM

12. 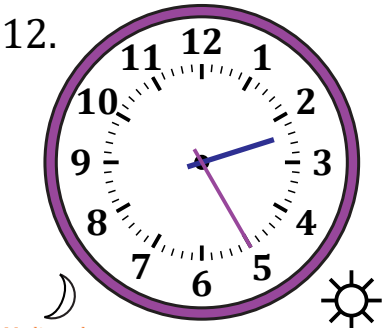

2:25 AM