Dibujar la Hora en Relojes Analógicos (G)

Nombre: _____ Fecha: _____

Dibuje cada hora en el reloj que tiene encima.

1.

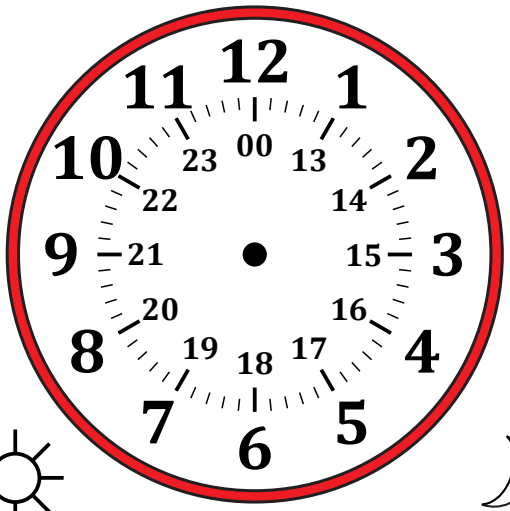

Mediodía Medianoche

19:52:30

2.

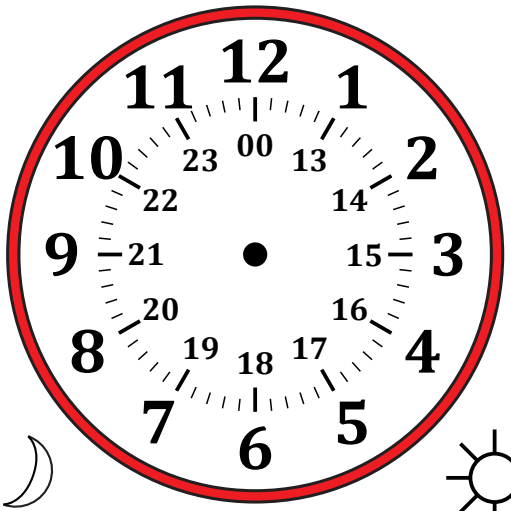

Medianoche Mediodía

03:38:00

3.

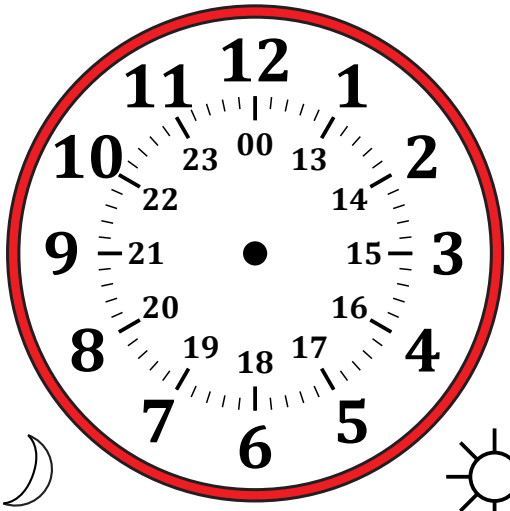

Medianoche Mediodía

09:37:00

4.

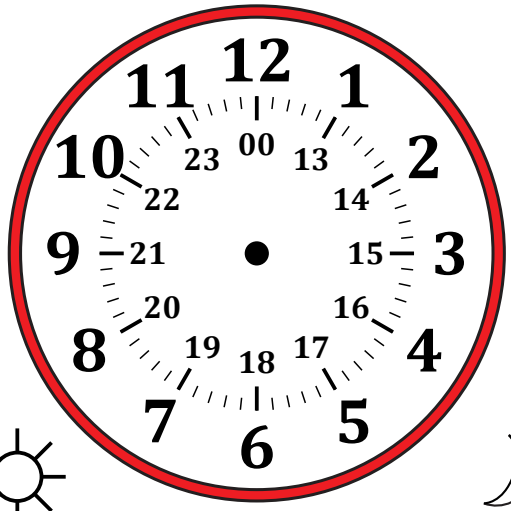

Mediodía Medianoche

12:02:30

Dibujar la Hora en Relojes Analógicos (G) Respuestas

Nombre: _____ Fecha: _____

Dibuje cada hora en el reloj que tiene encima.

1.

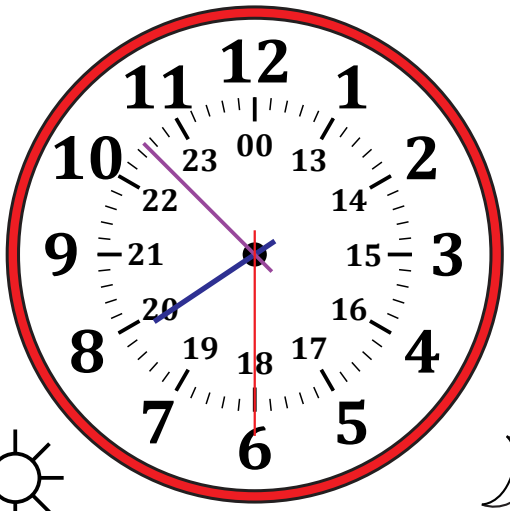

Mediodía Medianoche

19:52:30

2.

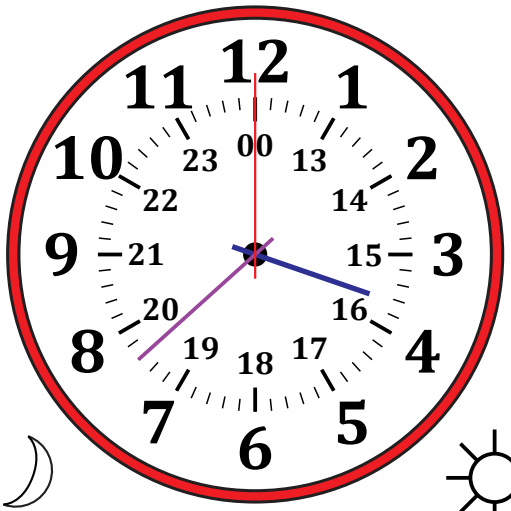

Medianoche Mediodía

03:38:00

3.

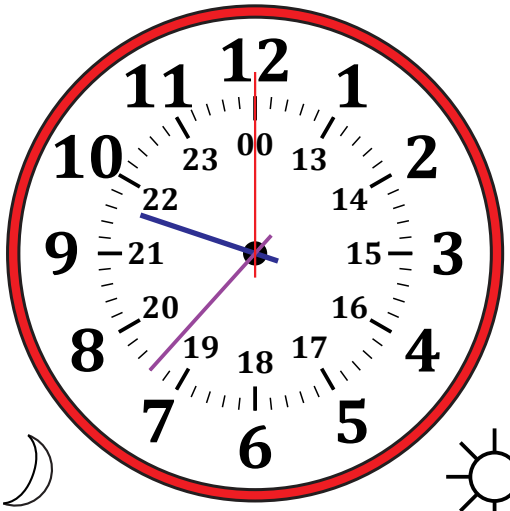

Medianoche Mediodía

09:37:00

4.

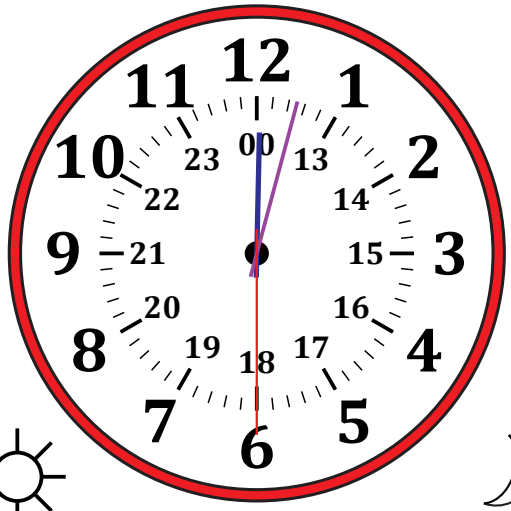

Mediodía Medianoche

12:02:30