Dibujar la Hora en Relojes Analógicos (A)

Nombre: _____ Fecha: _____

Dibuje cada hora en el reloj que tiene encima.

1.

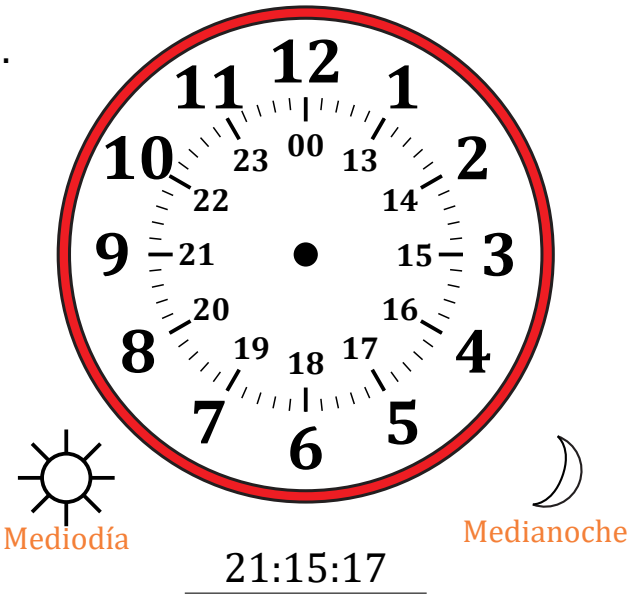

21:15:17

2.

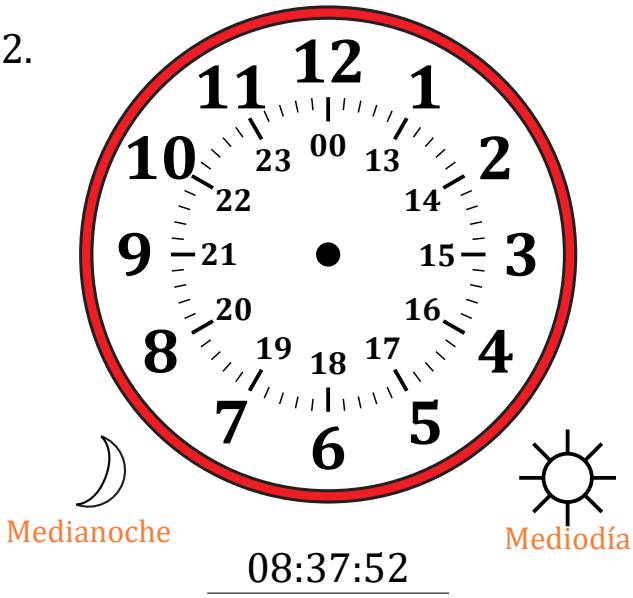

08:37:52

3.

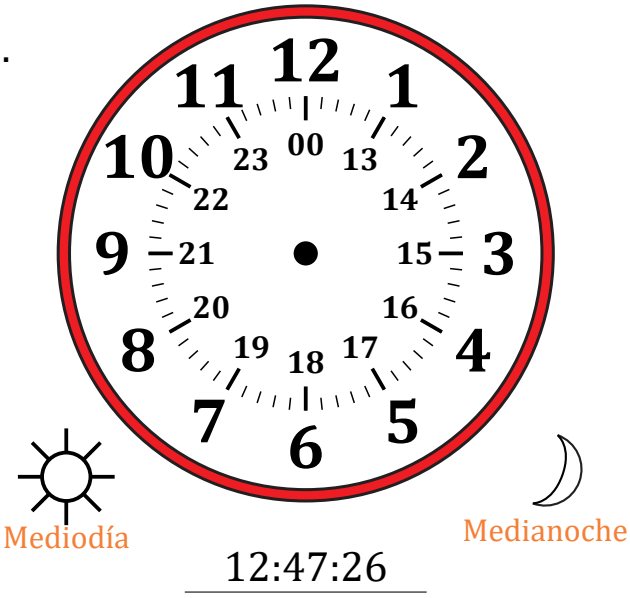

12:47:26

4.

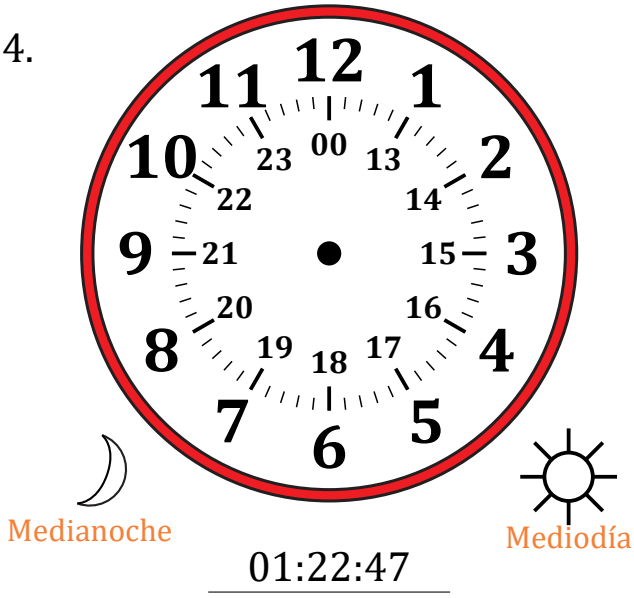

01:22:47

Dibujar la Hora en Relojes Analógicos (A) Respuestas

Nombre: _____ Fecha: _____

Dibuje cada hora en el reloj que tiene encima.

1.

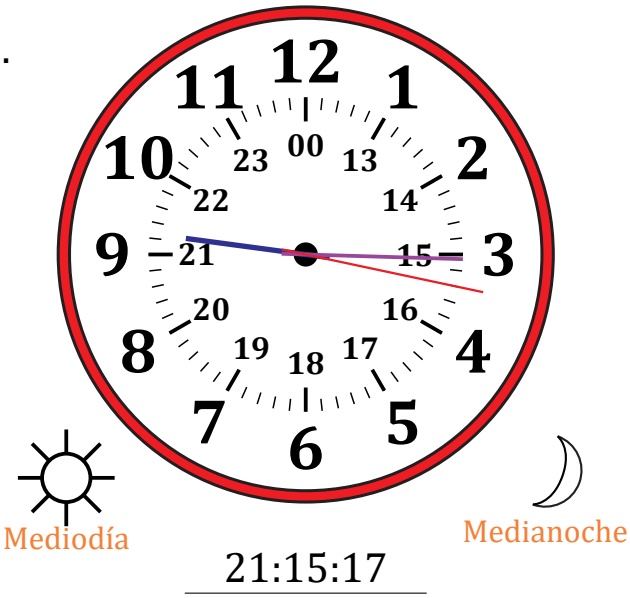

21:15:17

2.

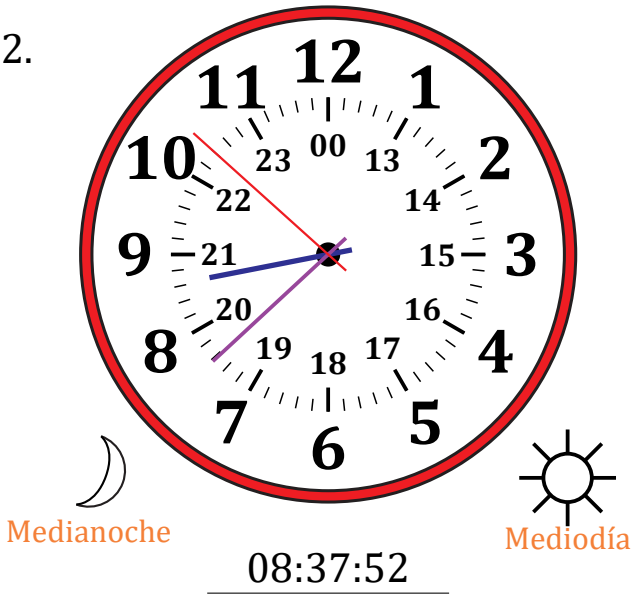

08:37:52

3.

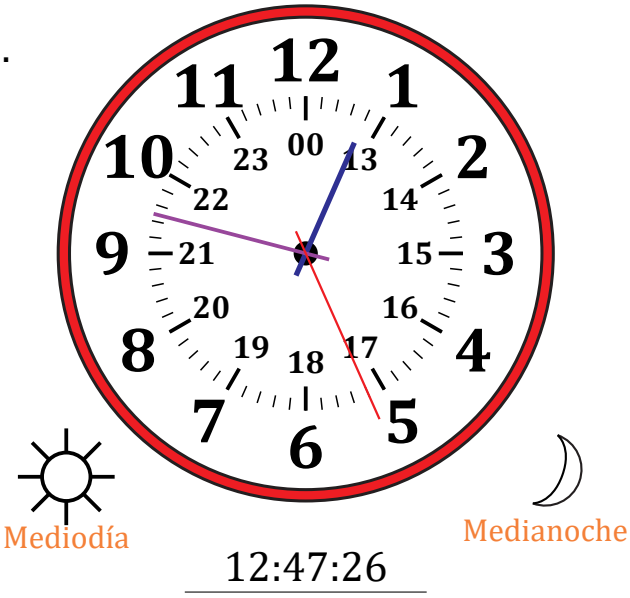

12:47:26

4.

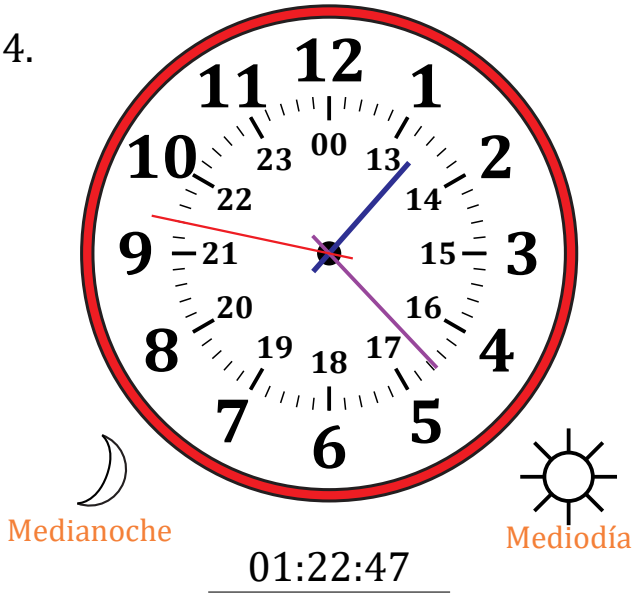

01:22:47