Dibujar la Hora en Relojes Analógicos (A)

Nombre: _____ Fecha: _____

Dibuje cada hora en el reloj que tiene encima.

1. 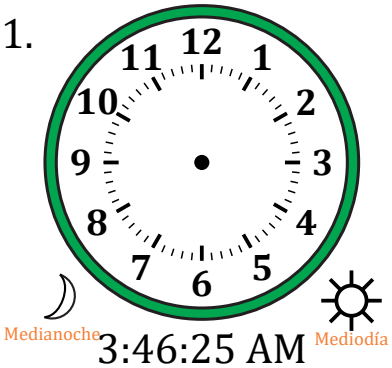

3:46:25 AM

2. 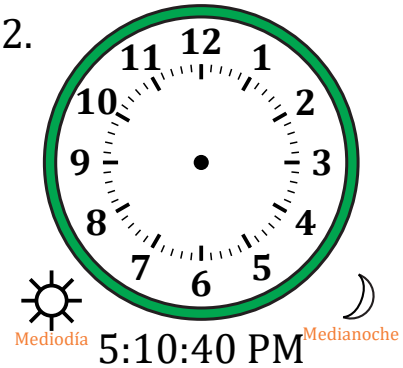

5:10:40 PM

3. 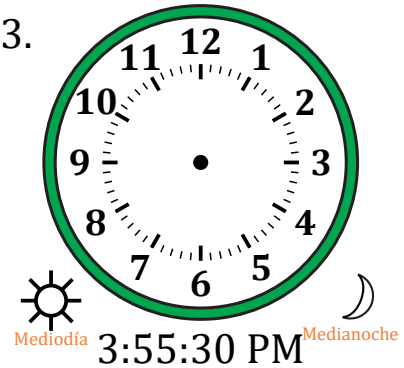

3:55:30 PM

4. 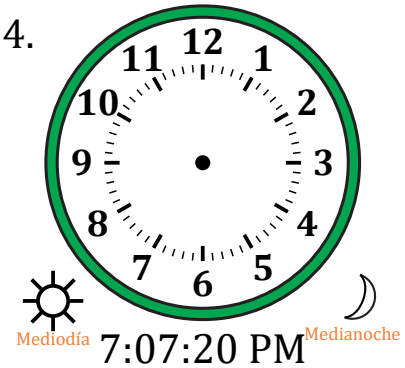

7:07:20 PM

5. 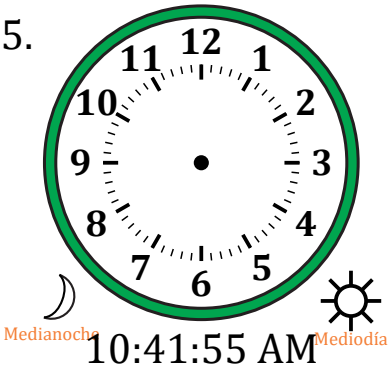

10:41:55 AM

6. 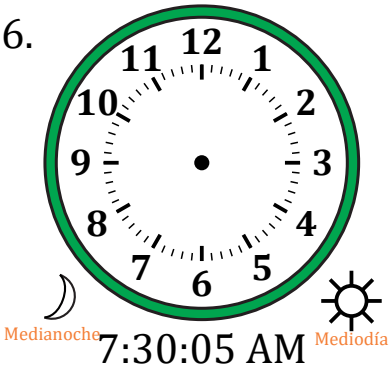

7:30:05 AM

7. 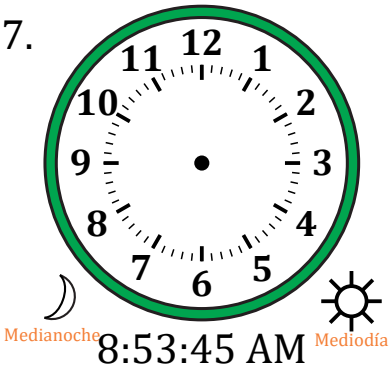

8:53:45 AM

8. 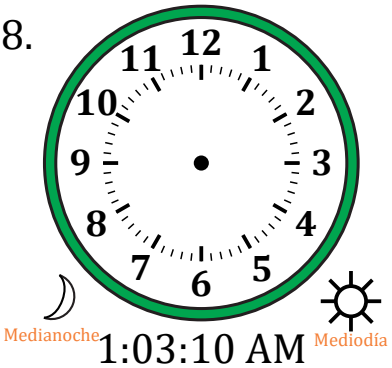

1:03:10 AM

9. 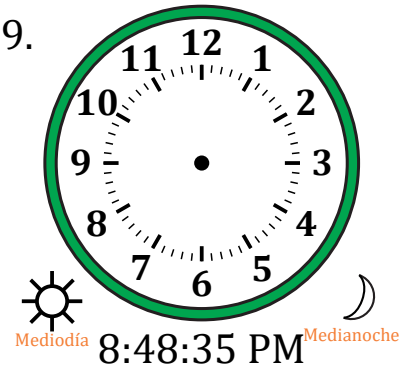

8:48:35 PM

10. 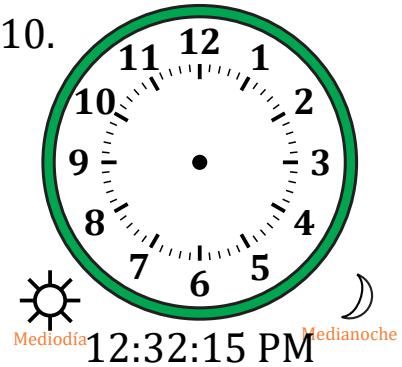

12:32:15 PM

11. 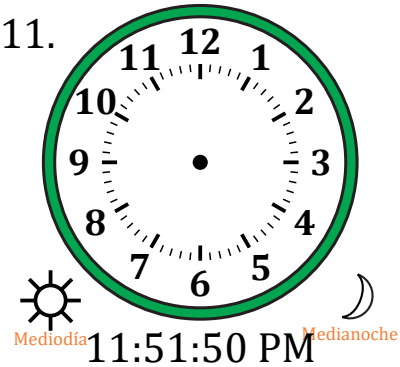

11:51:50 PM

12. 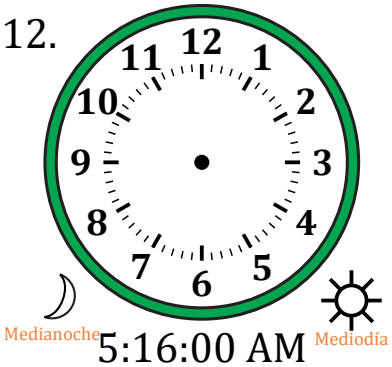

5:16:00 AM

Dibujar la Hora en Relojes Analógicos (A) Respuestas

Nombre: _____ Fecha: _____

Dibuje cada hora en el reloj que tiene encima.

1.
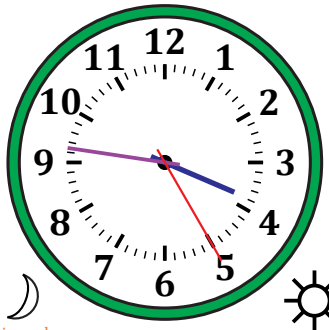

3:46:25 AM

2.
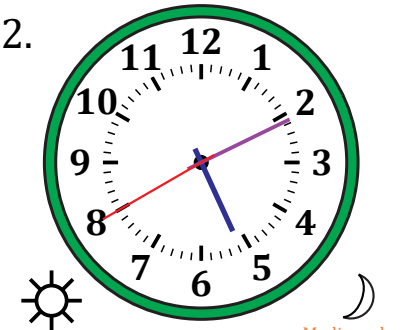

5:10:40 PM

3.
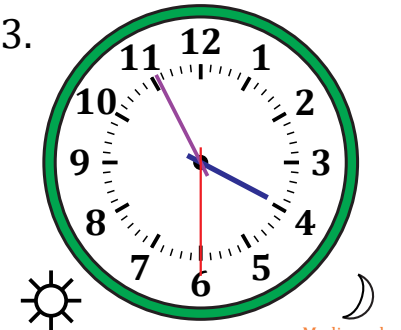

3:55:30 PM

4.
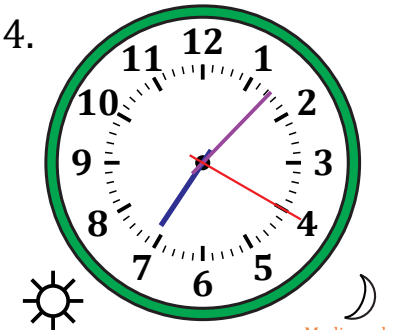

7:07:20 PM

5.
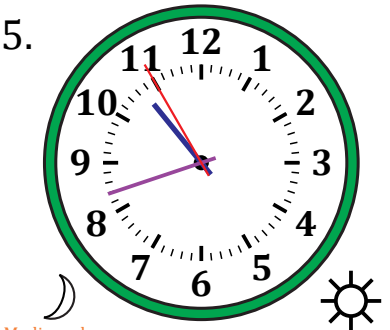

10:41:55 AM

6.
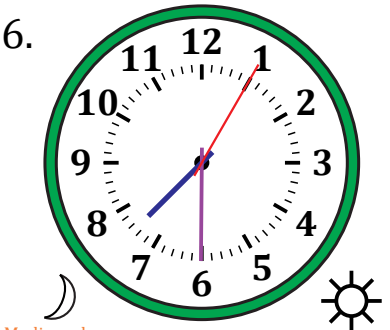

7:30:05 AM

7.
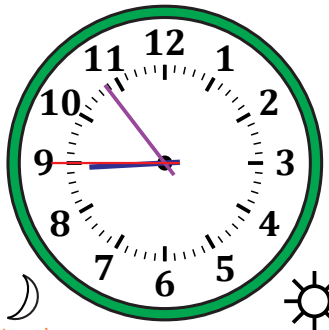

8:53:45 AM

8.
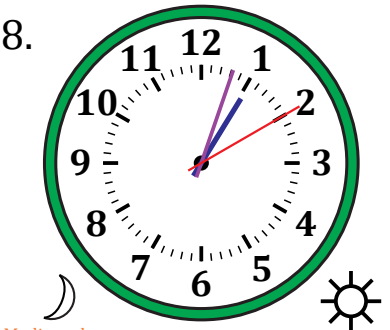

1:03:10 AM

9.
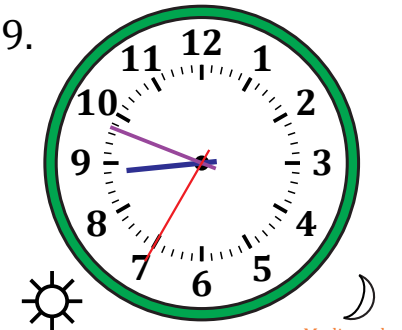

8:48:35 PM

10.
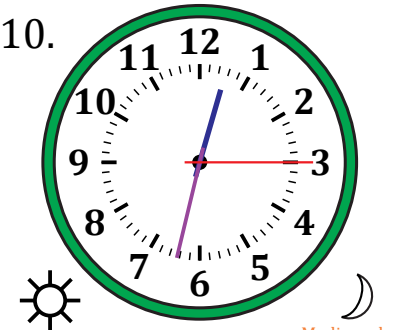

12:32:15 PM

11.
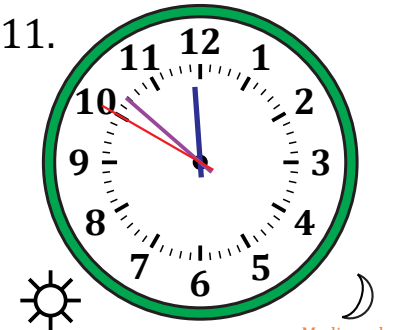

11:51:50 PM

12.
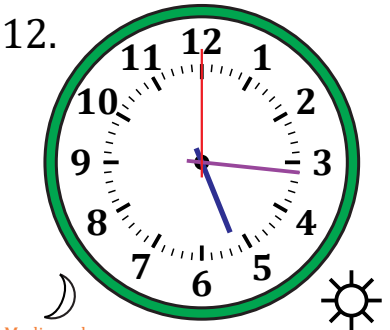

5:16:00 AM