Representar la Hora (J)

Dibuje en cada reloj la hora que aparece debajo.

1.
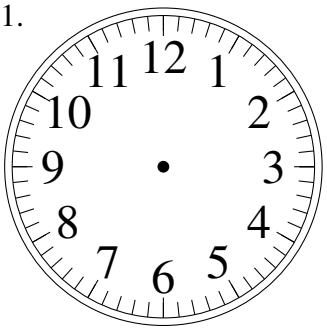
12:09

2.
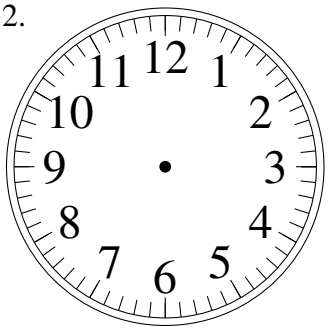
10:37

3.
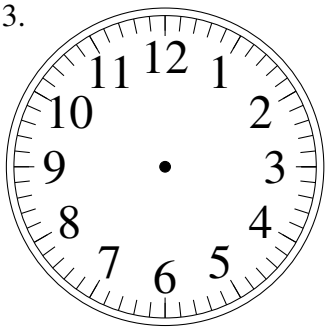
11:54

4.
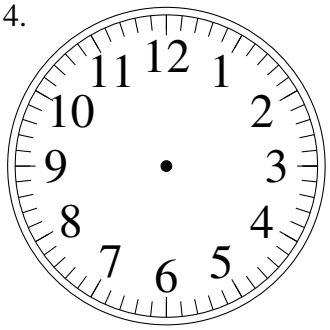
8:06

5.
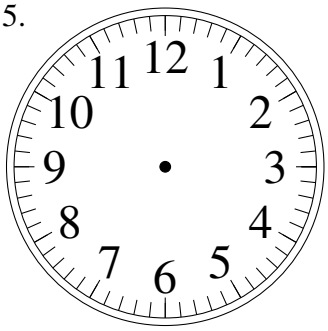
6:37

6.
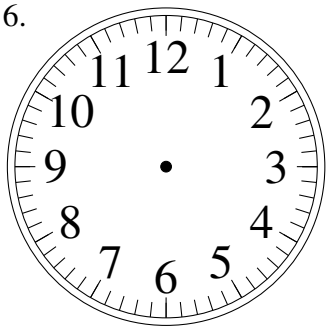
10:29

7.
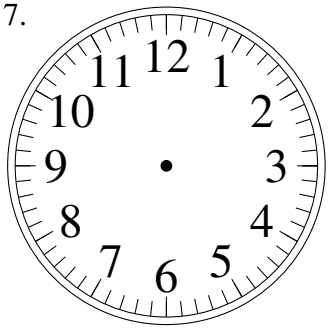
1:34

8.
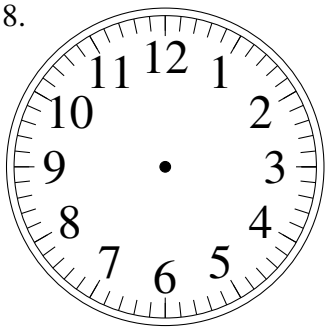
1:48

9.
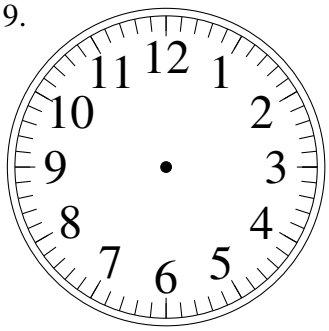
6:21

10.
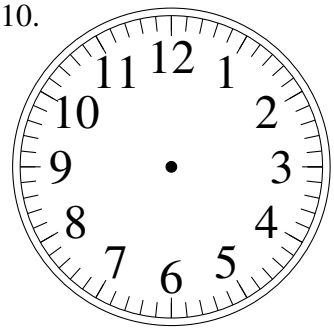
6:58

11.
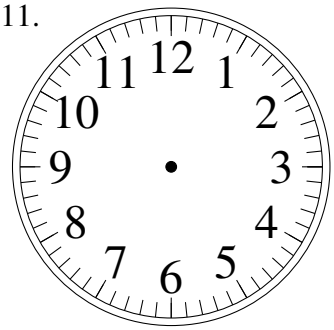
2:20

12.
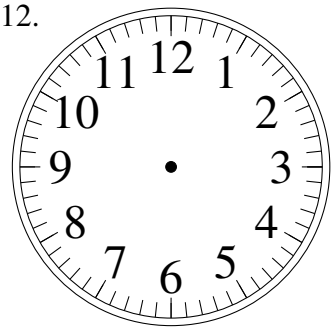
12:57

Representar la Hora (J) Respuestas

Dibuje en cada reloj la hora que aparece debajo.

1.
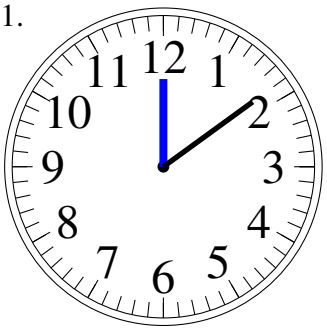
12:09

2.
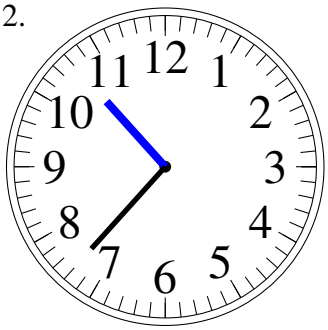
10:37

3.
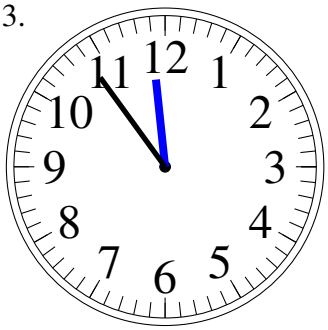
11:54

4.
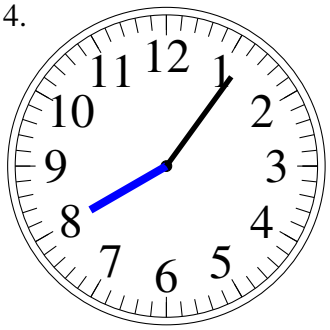
8:06

5.
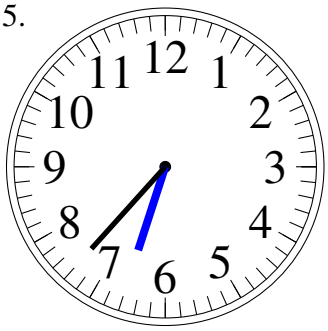
6:37

6.
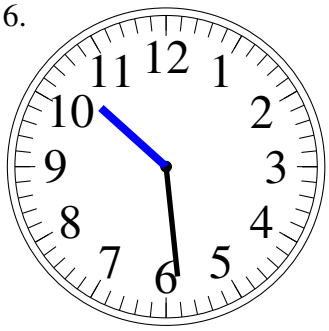
10:29

7.
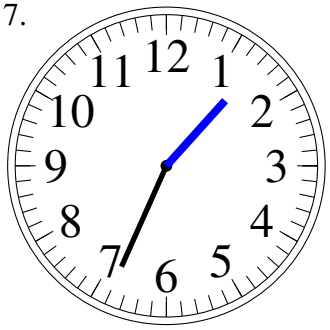
1:34

8.
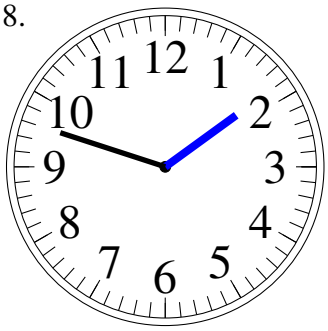
1:48

9.
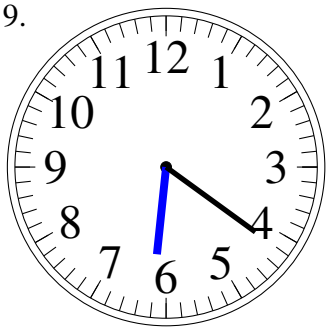
6:21

10.
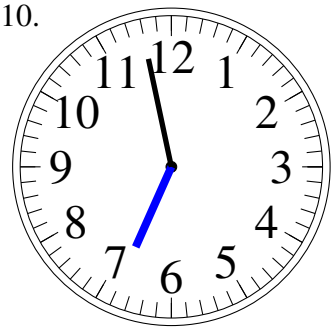
6:58

11.
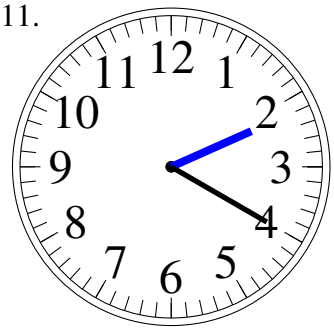
2:20

12.
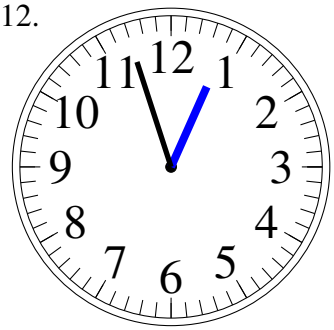
12:57