Representar Números (H)

¿Qué número se muestra en cada grupo de bloques base diez?

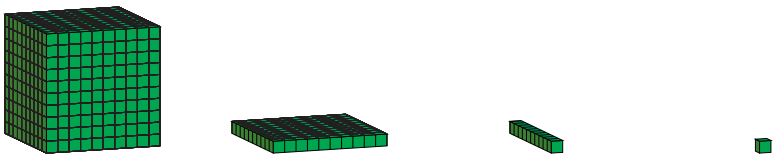

1000 100 10 1

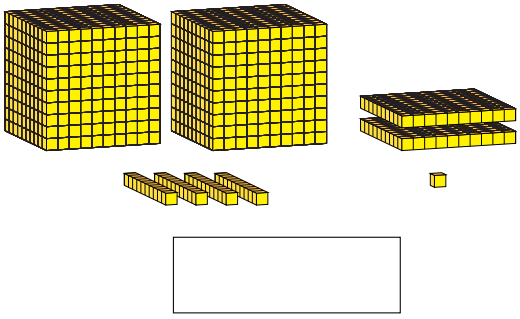

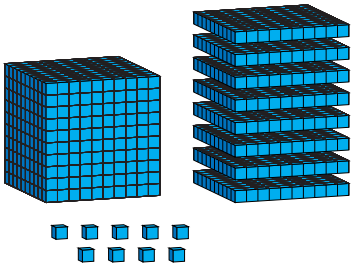

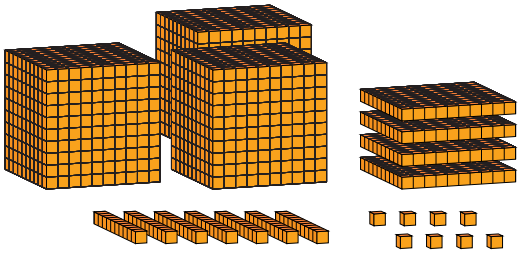

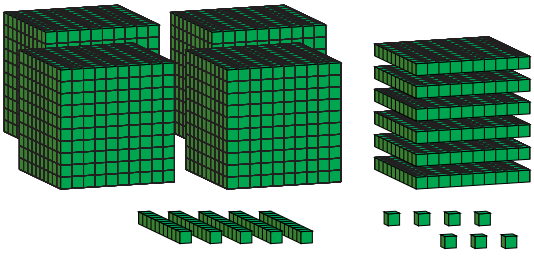

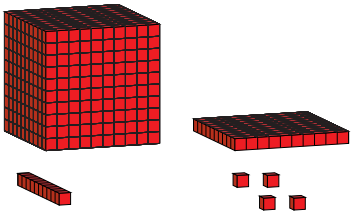

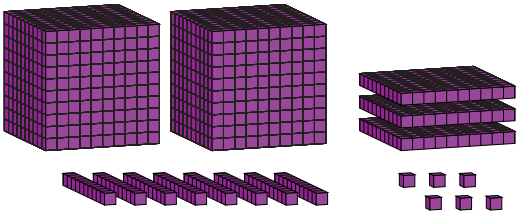

Representar Números (H) Respuestas

¿Qué número se muestra en cada grupo de bloques base diez?

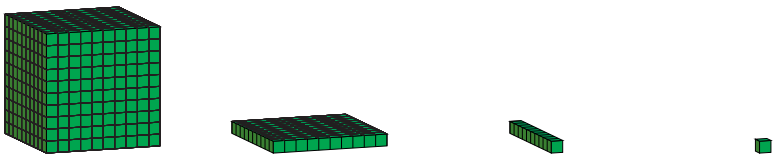

1000 100 10 1

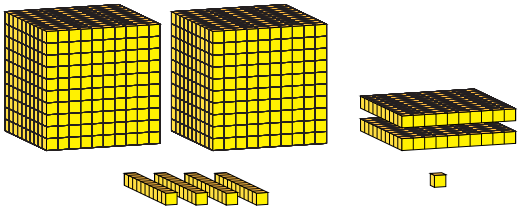

2241

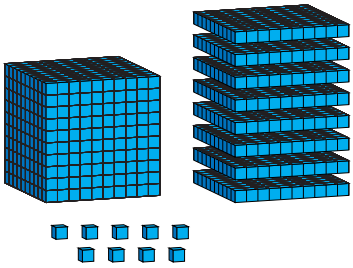

1809

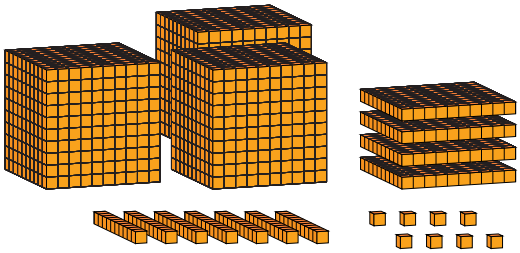

3478

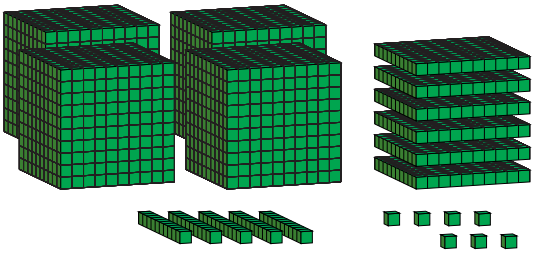

4657

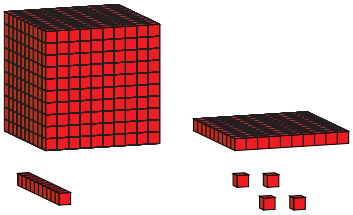

1114

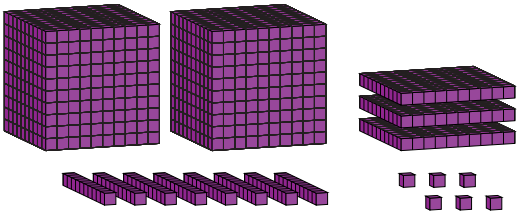

2386