Representar Números (F)

¿Qué número se muestra en cada grupo de bloques base diez?

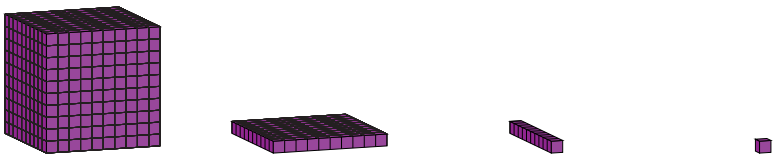

1000 100 10 1

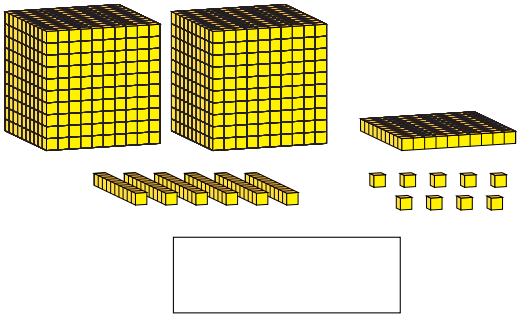

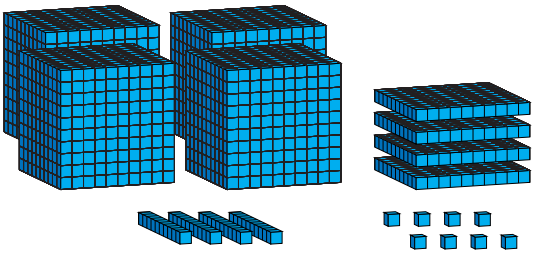

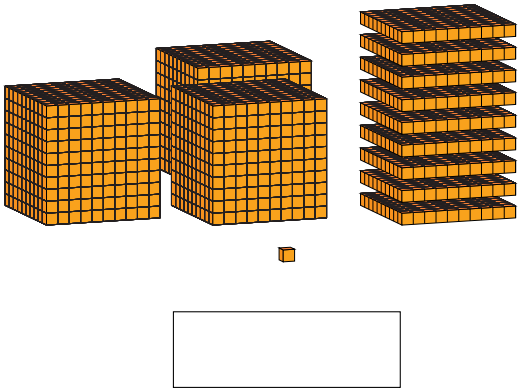

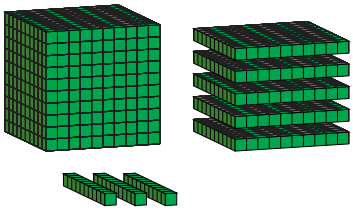

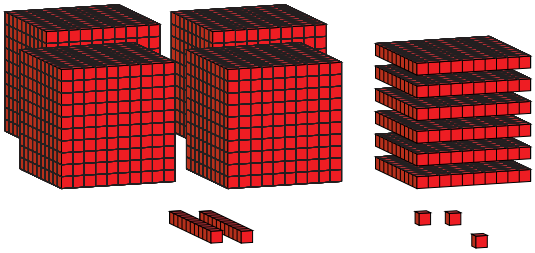

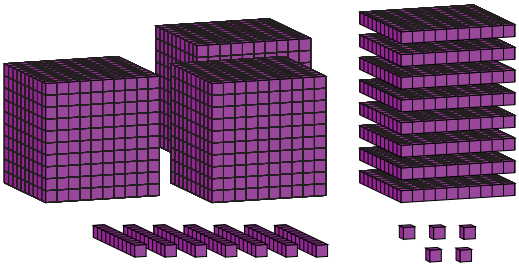

Representar Números (F) Respuestas

¿Qué número se muestra en cada grupo de bloques base diez?

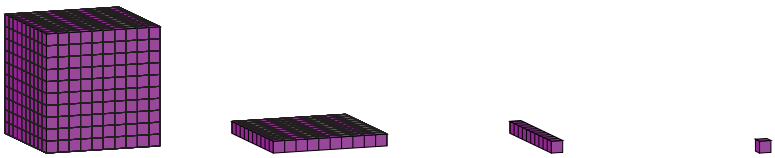

1000 100 10 1

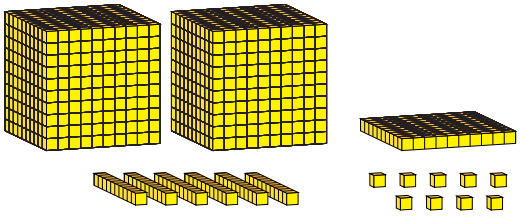

2169

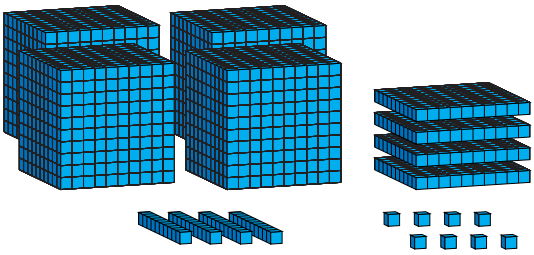

4448

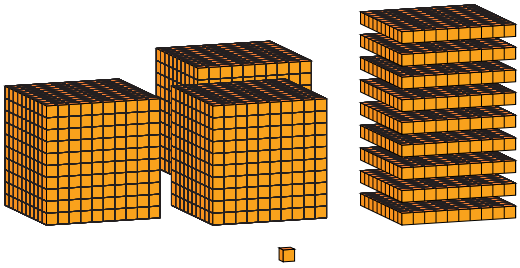

3901

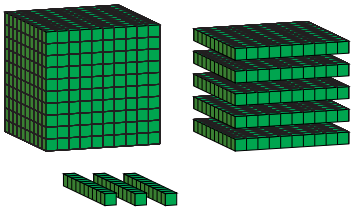

1530

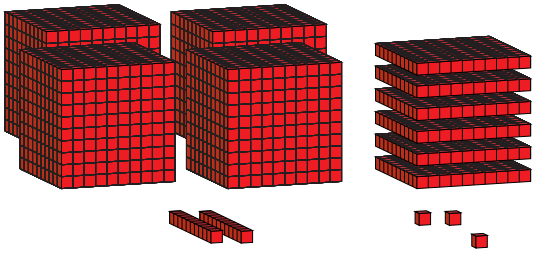

4623

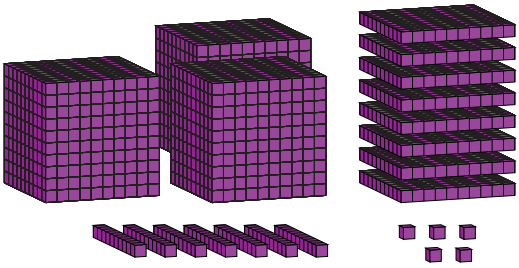

3875