Representar Números (B)

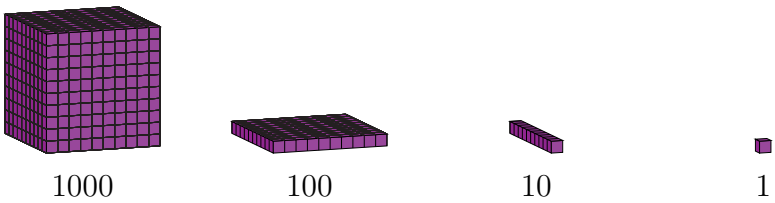

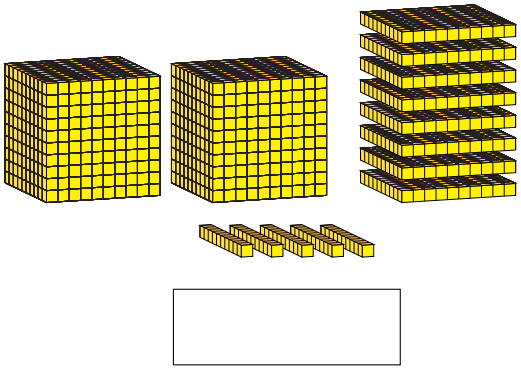

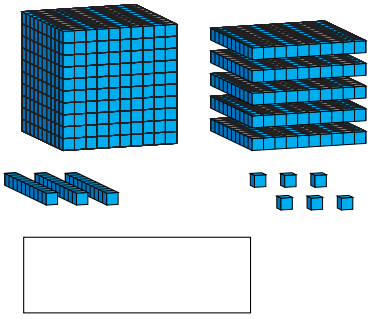

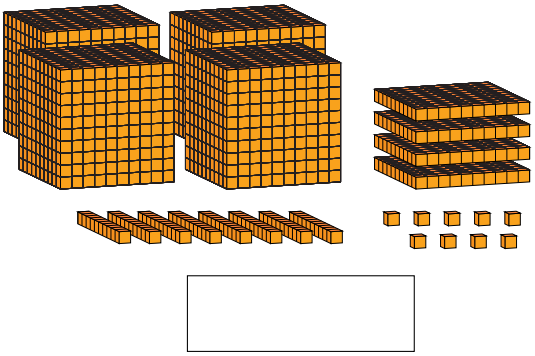

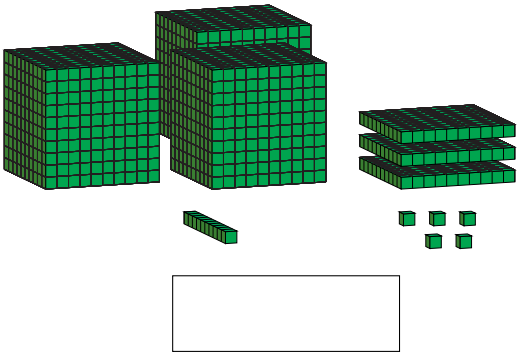

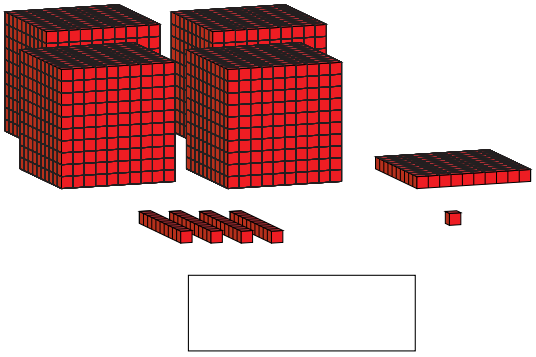

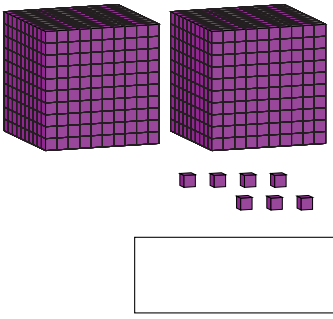

¿Qué número se muestra en cada grupo de bloques base diez?

Representar Números (B) Respuestas

¿Qué número se muestra en cada grupo de bloques base diez?

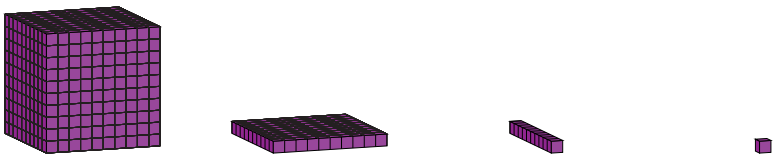

1000 100 10 1

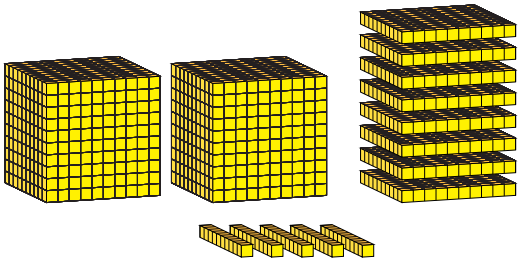

2850

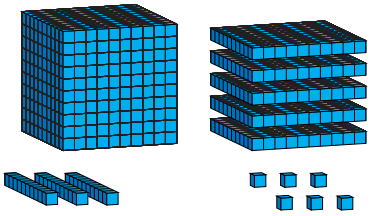

1536

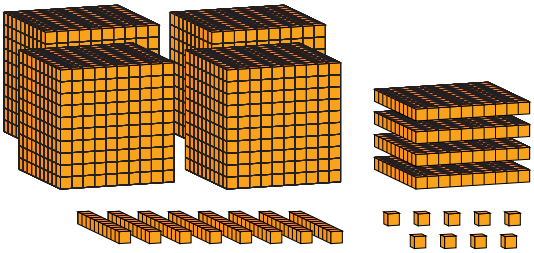

4489

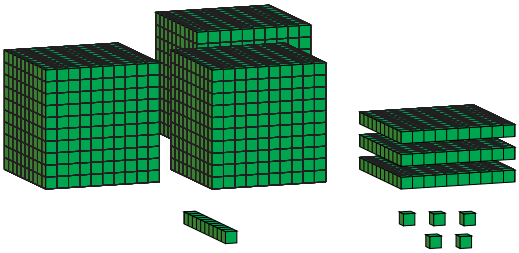

3315

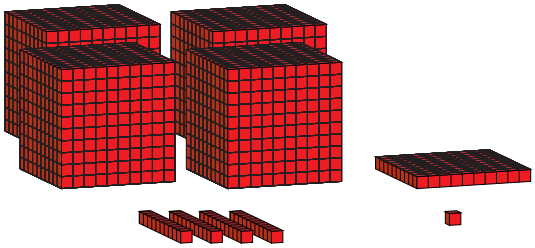

4141

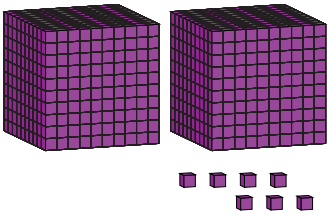

2007